# Shapes Worksheets

cuizus

Name: _____ Date: _____

Grade: _____ Score: _____

Count and identify the shape (upto 20)

| | |
|---|---|
| | 3 pluses |
| | |
| | |
| | |
| | |
| | |
| | |

# Shapes Worksheets

cuizus

Name: _____ Date: _____

Grade: _____ Score: _____

Count and identify the shape (upto 20)

| | |
|---|---|
| 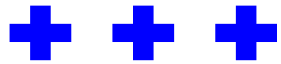 | 3 pluses |
| 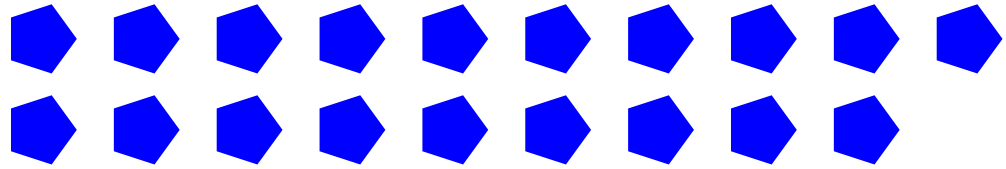 | 19 pentagons |
| 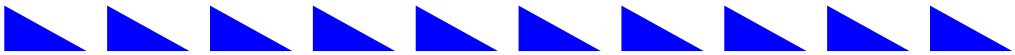 | 10 right_triangles |
| 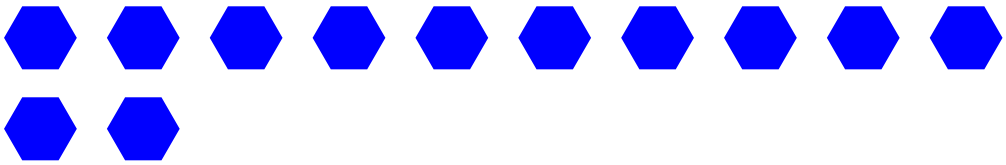 | 12 hexagons |
| 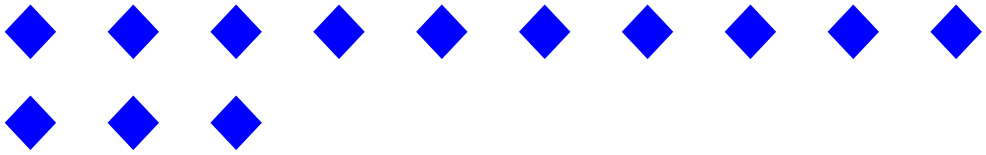 | 13 diamonds |
| 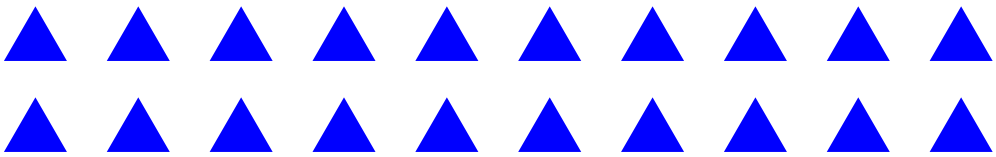 | 20 triangles |
| 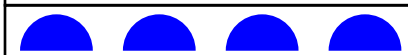 | 4 semicircles |
| 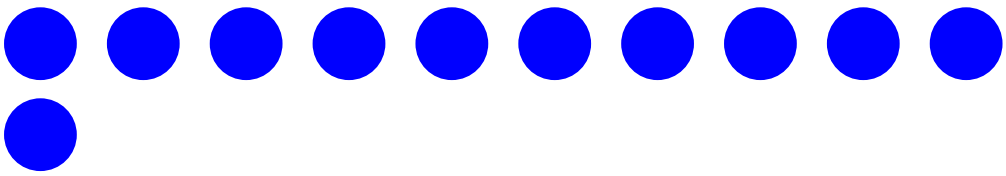 | 11 circles |

For more printable math worksheets, visit www.cuizus.com