# Shapes Worksheets

cuizus

Name: _____ Date: _____

Grade: _____ Score: _____

Count and identify the shape (upto 30)

| | |
|---|---|
| 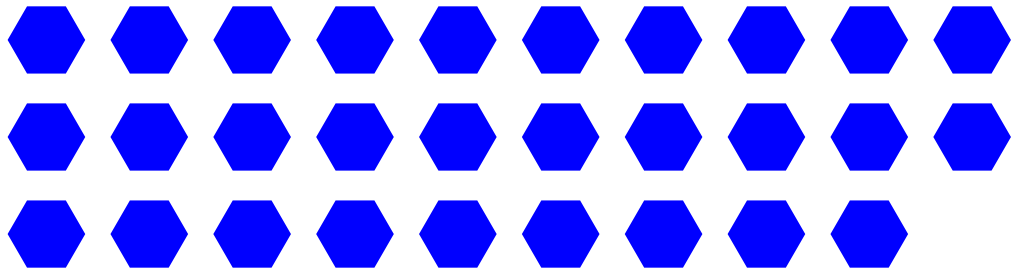 | 29 hexagons |
| 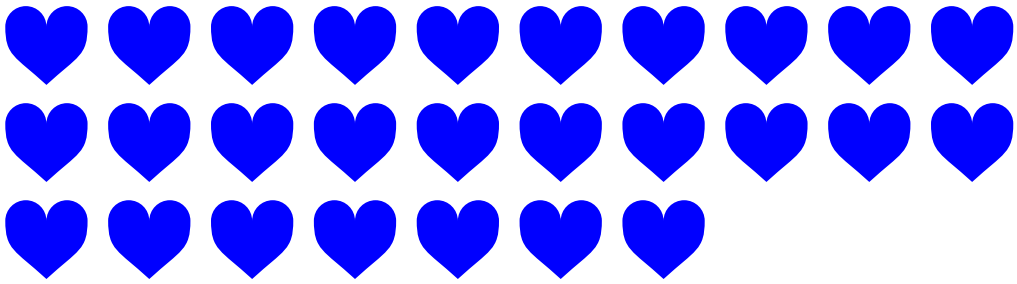 | |
| 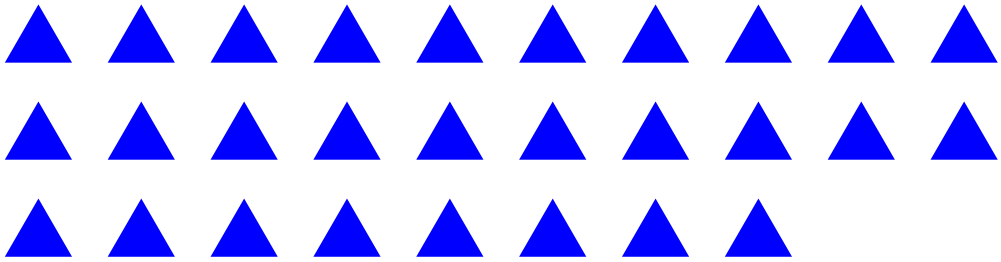 | |
| 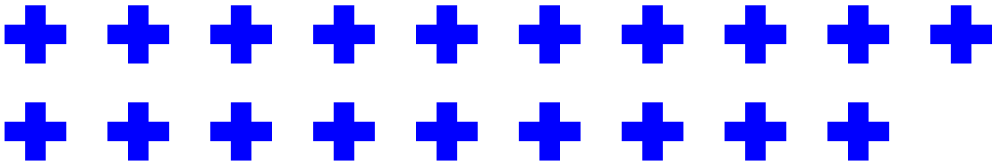 | |
| 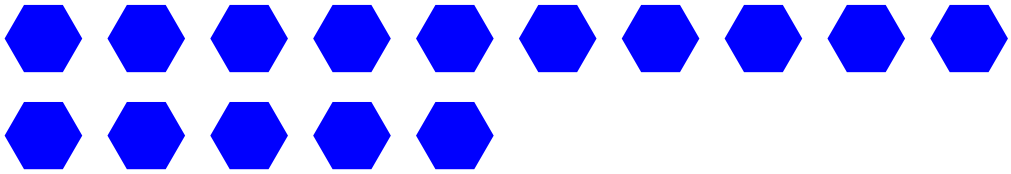 | |

For more printable math worksheets, visit www.cuizus.com

# Shapes Worksheets

cuizus

Name: _____ Date: _____

Grade: _____ Score: _____

Count and identify the shape (upto 30)

| | |
|---|---|
| 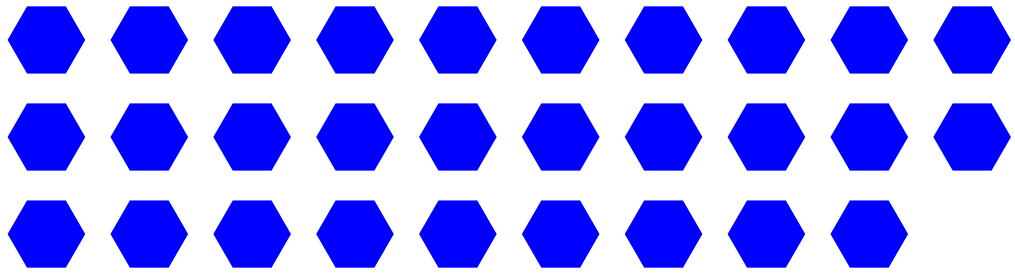 | 29 hexagons |
| 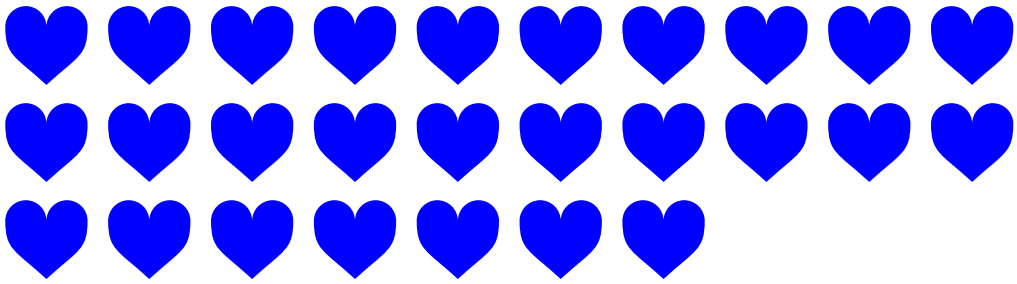 | 27 hearts |
| 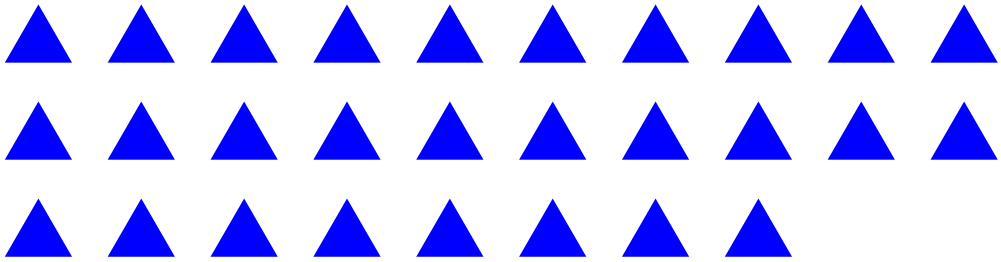 | 28 triangles |
| 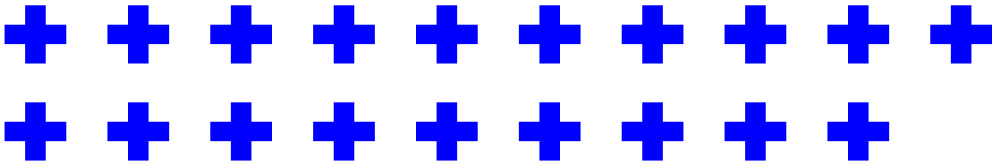 | 19 pluses |
| 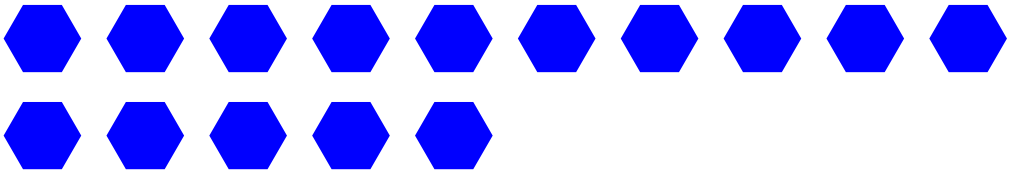 | 15 hexagons |

For more printable math worksheets, visit www.cuizus.com