Money Worksheets

cuizus

Name: _____ Date: _____

Grade: _____ Score: _____

Count the coins and write the total amount

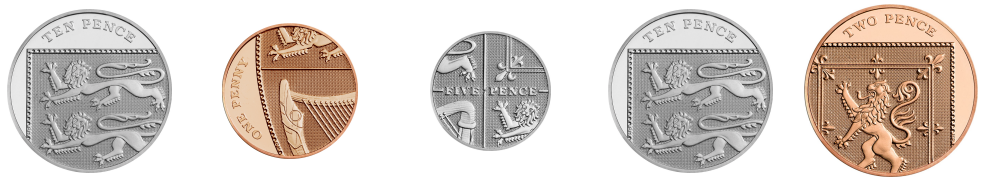	£ 0.28
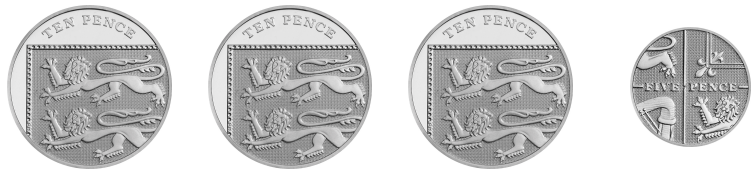	
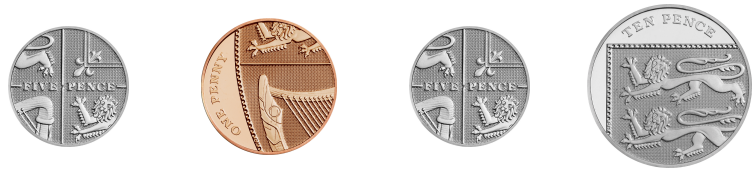	
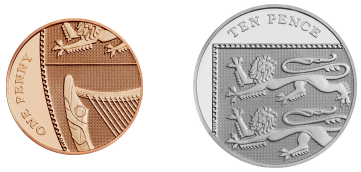	
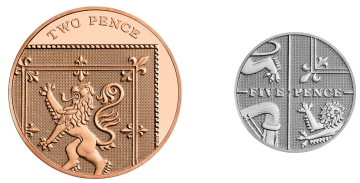	

Coin images from royalmint.com. Not to scale.

For more printable math worksheets, visit www.cuizus.com

Money Worksheets

cuizus

Name: _____ Date: _____

Grade: _____ Score: _____

Count the coins and write the total amount

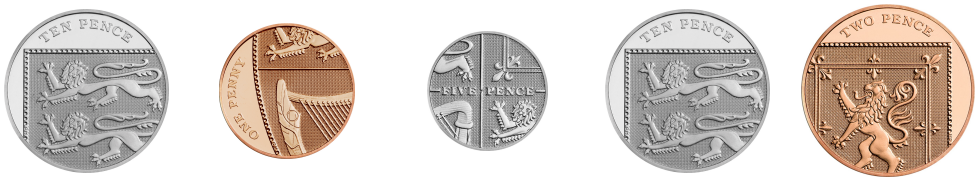	£ 0.28
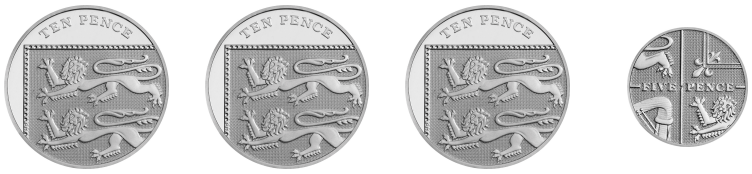	£ 0.35
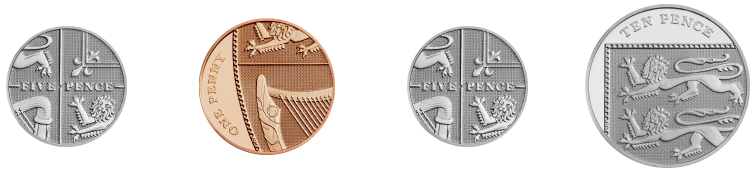	£ 0.21
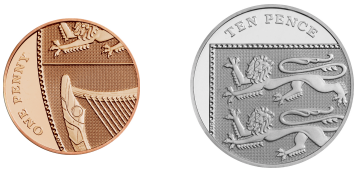	£ 0.11
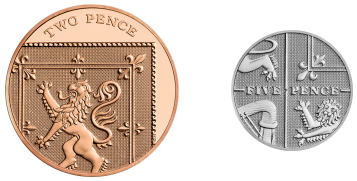	£ 0.07

Coin images from royalmint.com. Not to scale.