Money Worksheets

cuizus

Name: _____ Date: _____

Grade: _____ Score: _____

Count the coins and write the total amount

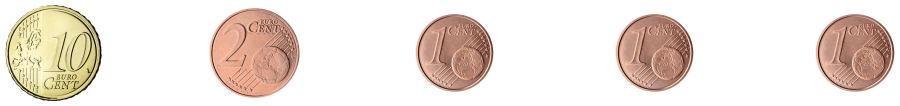	0.15
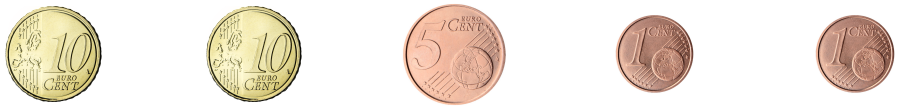	
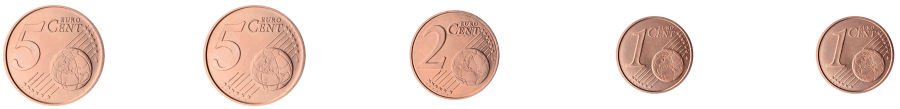	
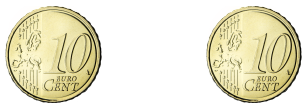	
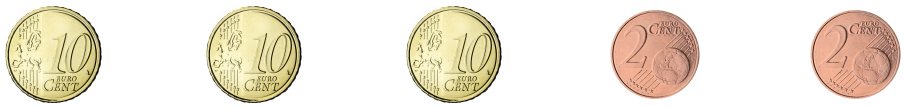	

Money Worksheets

cuizus

Name: _____ Date: _____

Grade: _____ Score: _____

Count the coins and write the total amount

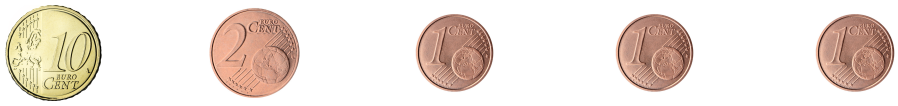	0.15
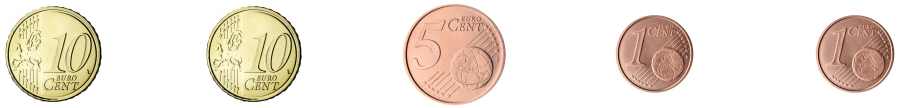	0.27
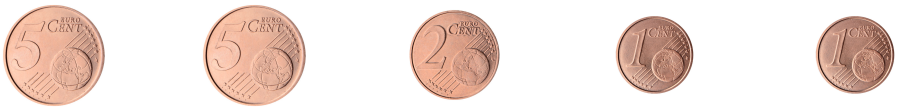	0.14
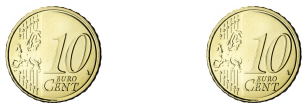	0.20
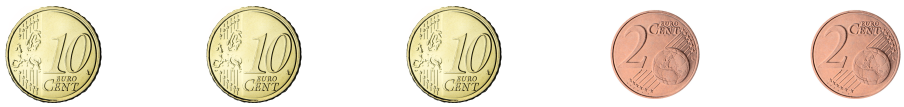	0.34

Coin images from ecb.europa.eu. Not to scale.

For more printable math worksheets, visit www.cuizus.com