Money Worksheets

cuizus

Name: _____ Date: _____

Grade: _____ Score: _____

Count the coins and write the total amount

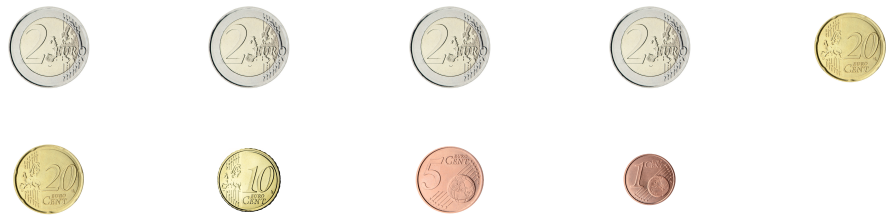	8.56
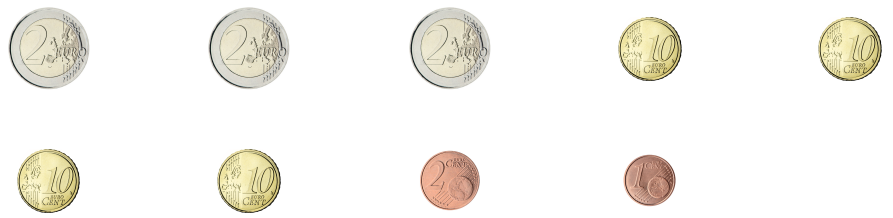	
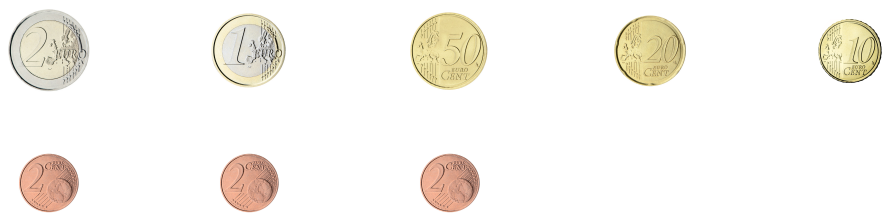	
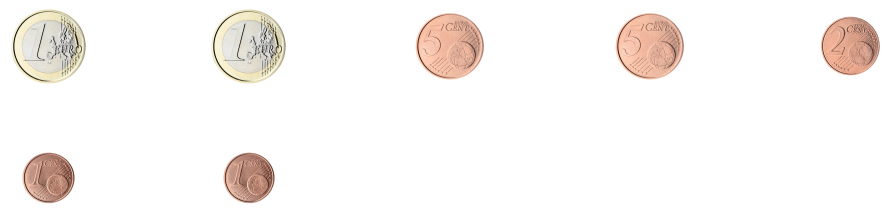	
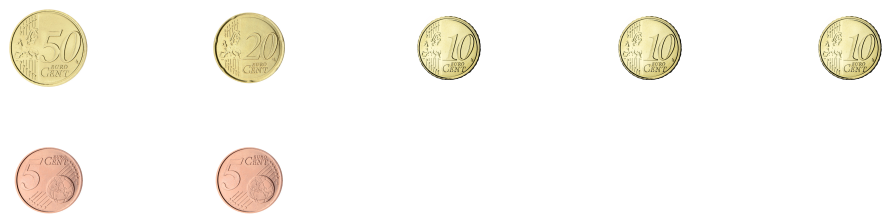	

Coin images from ecb.europa.eu. Not to scale.

For more printable math worksheets, visit www.cuizus.com

Money Worksheets

cuizus

Name: _____ Date: _____

Grade: _____ Score: _____

Count the coins and write the total amount

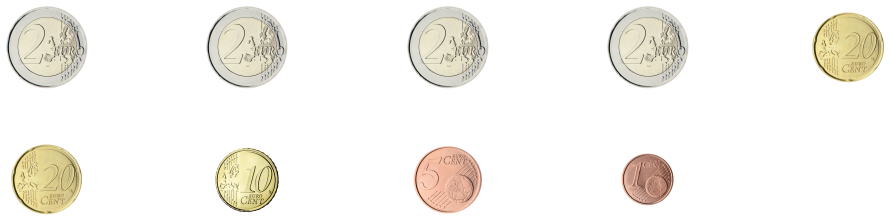	8.56
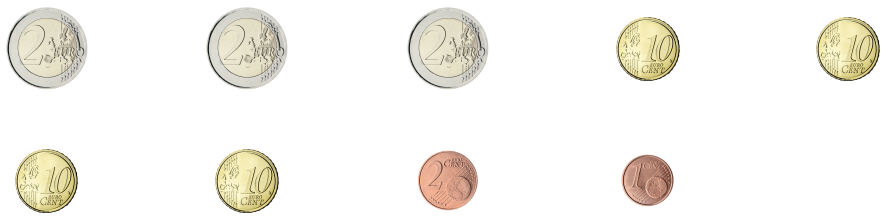	6.43
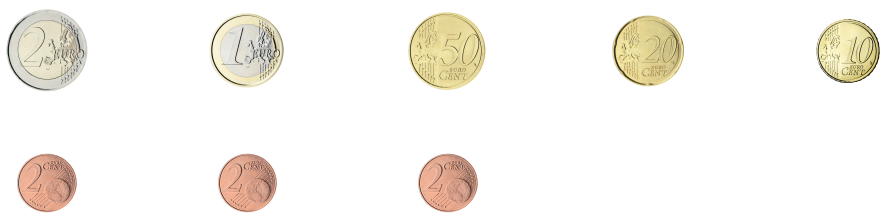	3.86
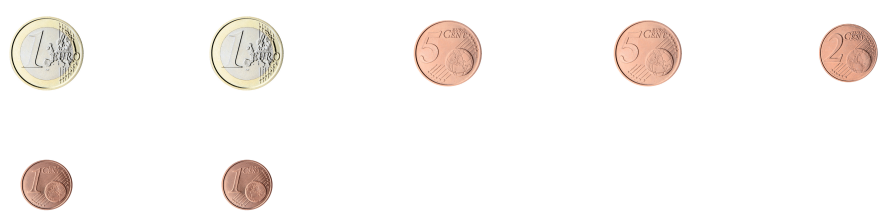	2.14
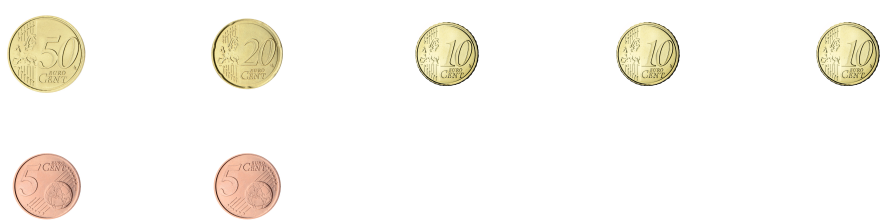	1.10

Coin images from ecb.europa.eu. Not to scale.

For more printable math worksheets, visit www.cuizus.com