Money Worksheets

cuizus

Name: _____ Date: _____

Grade: _____ Score: _____

Count the coins and write the total amount

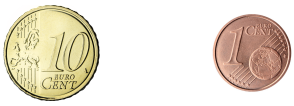	0.11
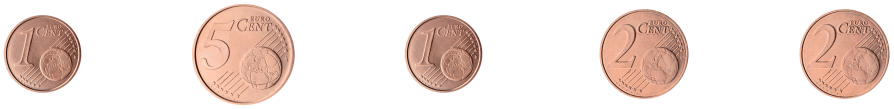	
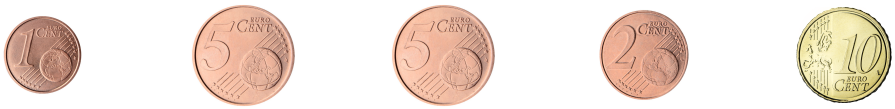	
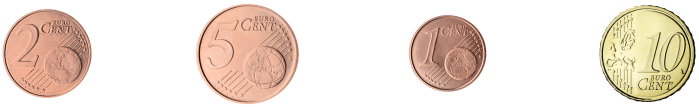	
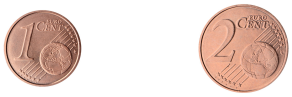	

Coin images from ecb.europa.eu. Not to scale.

For more printable math worksheets, visit www.cuizus.com

Money Worksheets

cuizus

Name: _____ Date: _____

Grade: _____ Score: _____

Count the coins and write the total amount

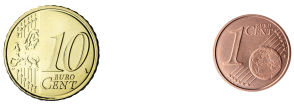	0.11
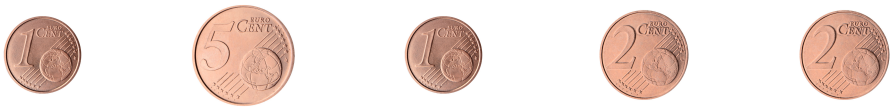	0.11
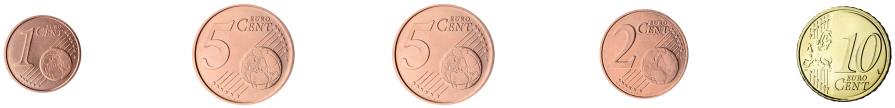	0.23
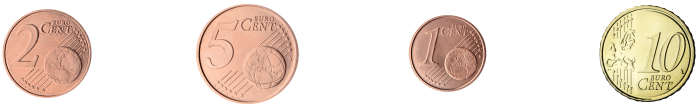	0.18
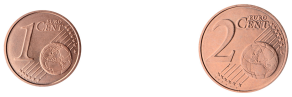	0.03

Coin images from ecb.europa.eu. Not to scale.

For more printable math worksheets, visit www.cuizus.com