Money Worksheets

cuizus

Name: _____ Date: _____

Grade: _____ Score: _____

Count the coins and write the total amount

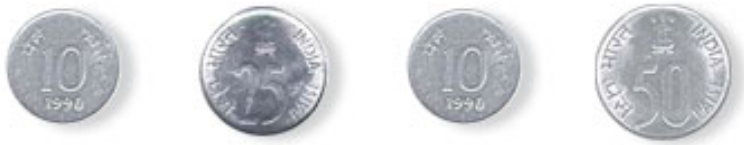	Rs. 0.95
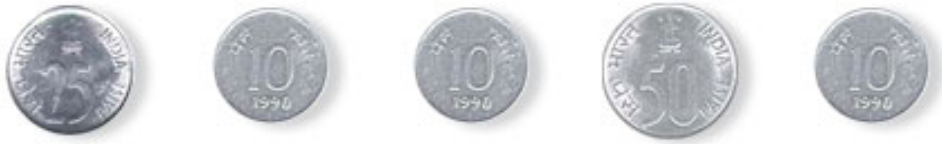	
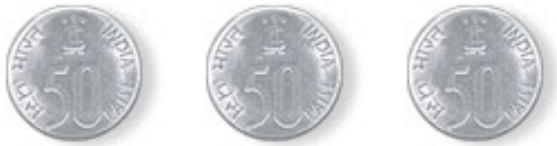	
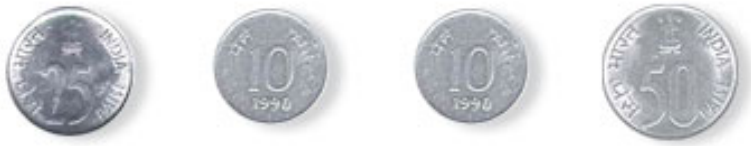	
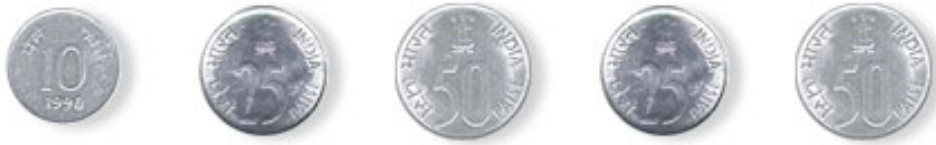	

Coin images from rbi.org.in. Not to scale.

For more printable math worksheets, visit www.cuizus.com

Money Worksheets

cuizus

Name: _____ Date: _____

Grade: _____ Score: _____

Count the coins and write the total amount

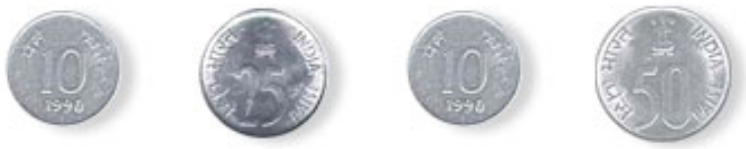	Rs. 0.95
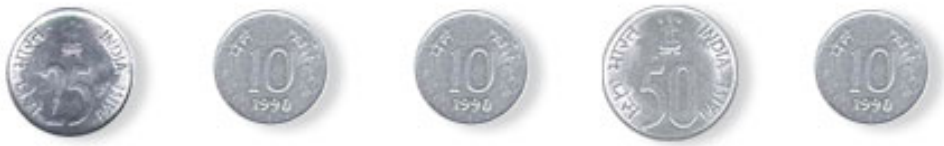	Rs. 1.05
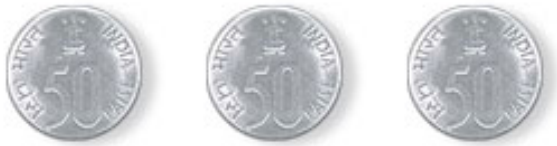	Rs. 1.50
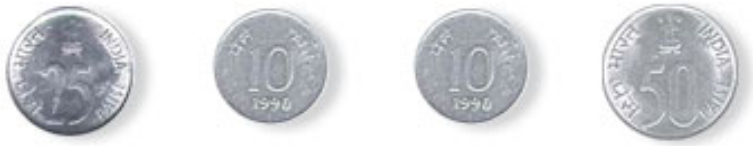	Rs. 0.95
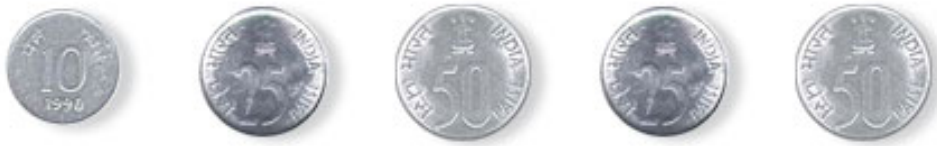	Rs. 1.60

Coin images from rbi.org.in. Not to scale.