Money Worksheets

cuizus

Name: _____ Date: _____

Grade: _____ Score: _____

Count the coins and write the total amount

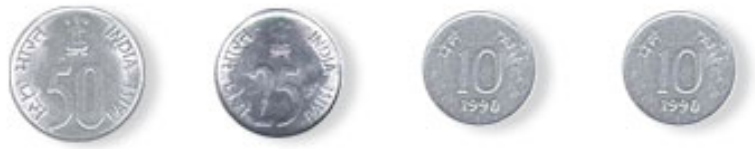	Rs. 0.95
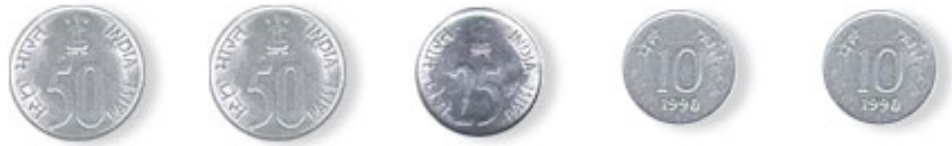	
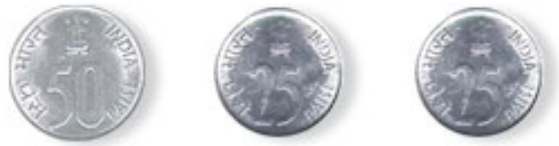	
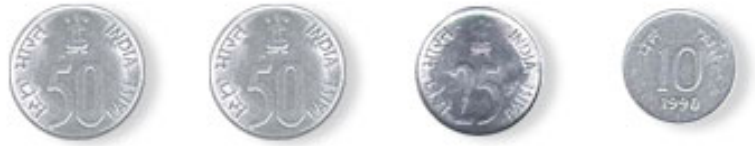	
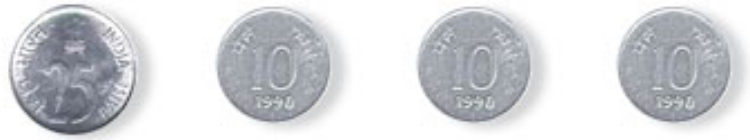	

Coin images from rbi.org.in. Not to scale.

For more printable math worksheets, visit www.cuizus.com

Money Worksheets

cuizus

Name: _____ Date: _____

Grade: _____ Score: _____

Count the coins and write the total amount

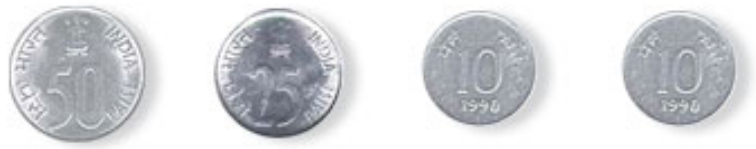	Rs. 0.95
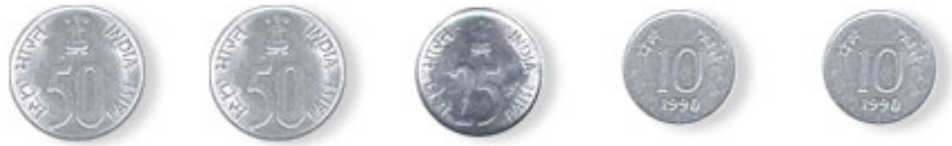	Rs. 1.45
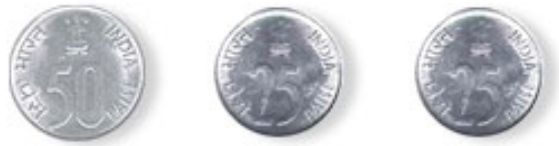	Rs. 1.00
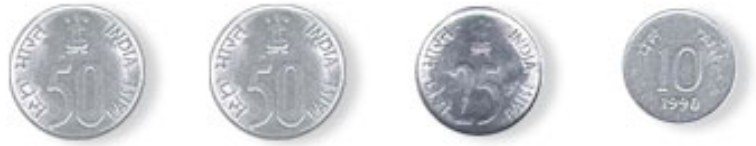	Rs. 1.35
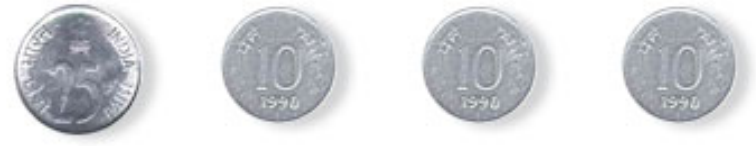	Rs. 0.55

Coin images from rbi.org.in. Not to scale.

For more printable math worksheets, visit www.cuizus.com