Money Worksheets

cuizus

Name: _____ Date: _____

Grade: _____ Score: _____

Count the coins and write the total amount

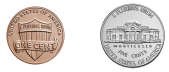	$ 0.06	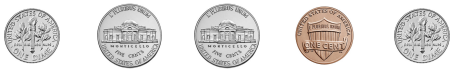	
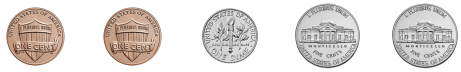		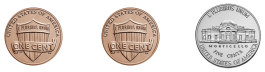	
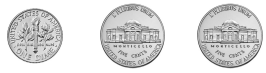		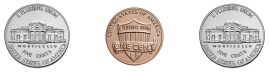	
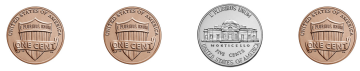		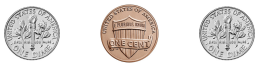	
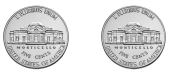		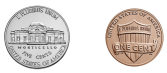	

Money Worksheets

cuizus

Name: _____ Date: _____

Grade: _____ Score: _____

Count the coins and write the total amount

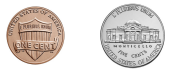	$ 0.06	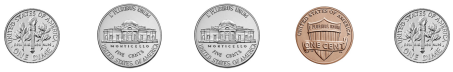	$ 0.31
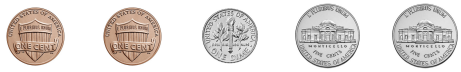	$ 0.22	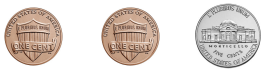	$ 0.07
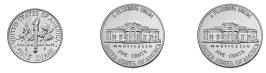	$ 0.20	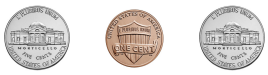	$ 0.11
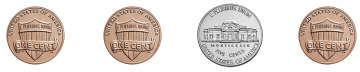	$ 0.08	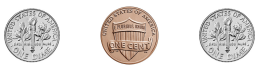	$ 0.21
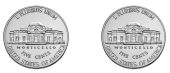	$ 0.10	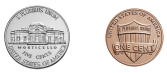	$ 0.06

Coin images from usmint.gov. Not to scale.

For more printable math worksheets, visit www.cuizus.com