Money Worksheets

cuizus

Name: _____ Date: _____

Grade: _____ Score: _____

Count the coins and write the total amount

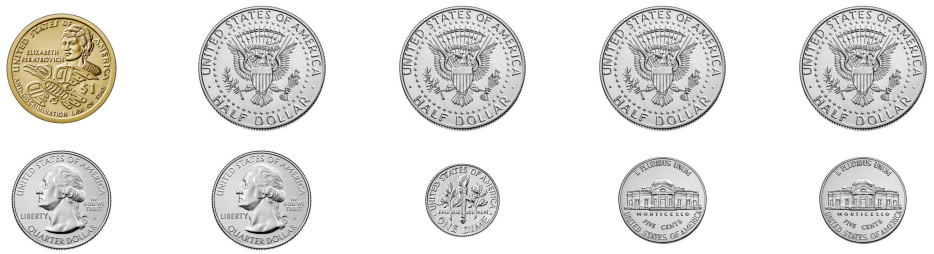	$ 3.70
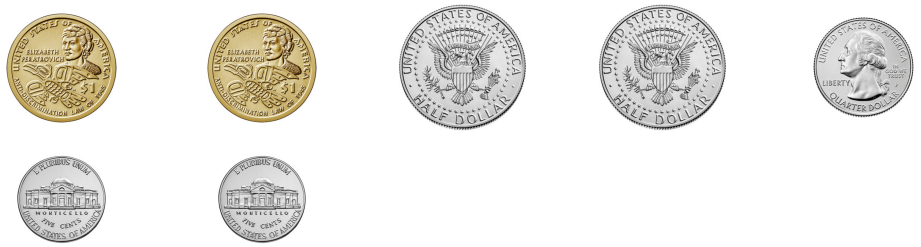	
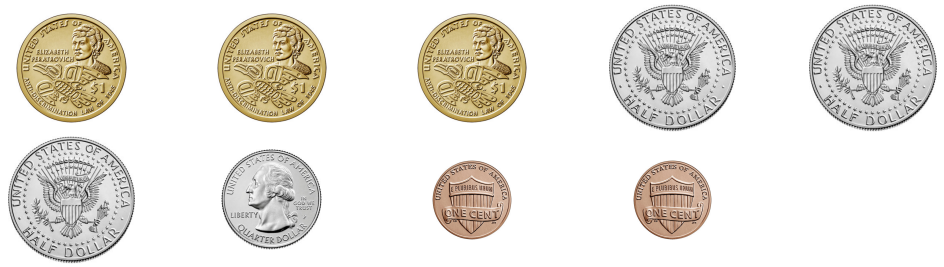	
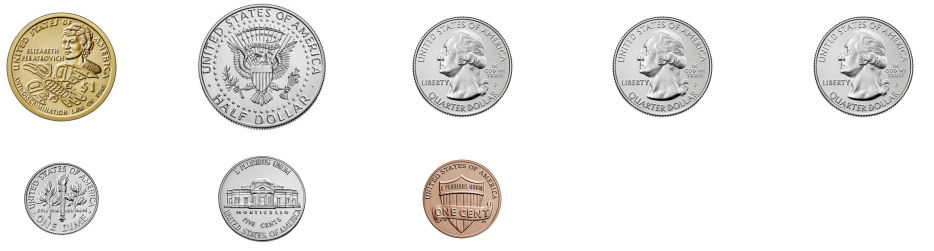	
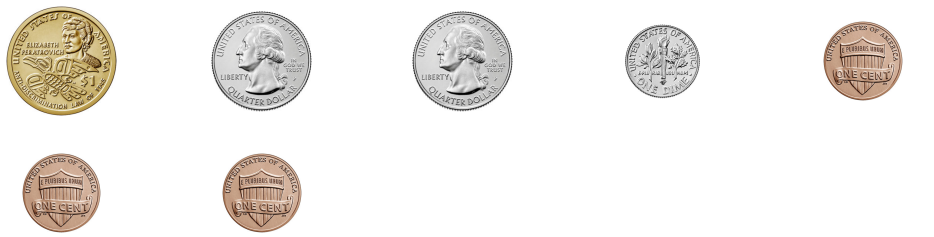	

Coin images from usmint.gov. Not to scale.

For more printable math worksheets, visit www.cuizus.com

Money Worksheets

cuizus

Name: _____ Date: _____

Grade: _____ Score: _____

Count the coins and write the total amount

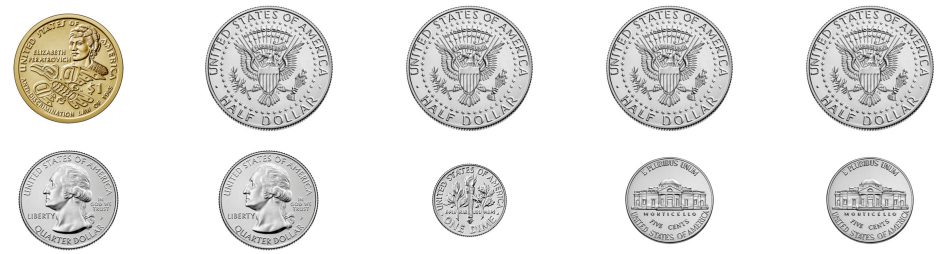	$ 3.70
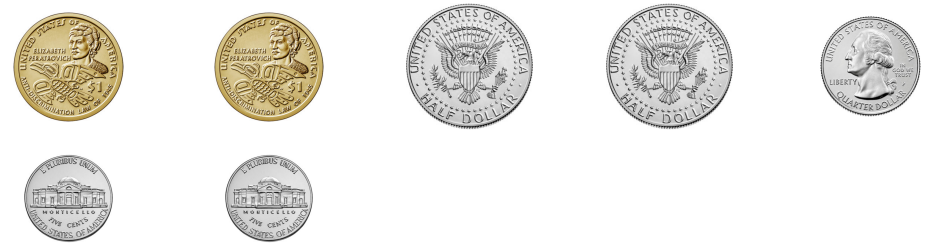	$ 3.35
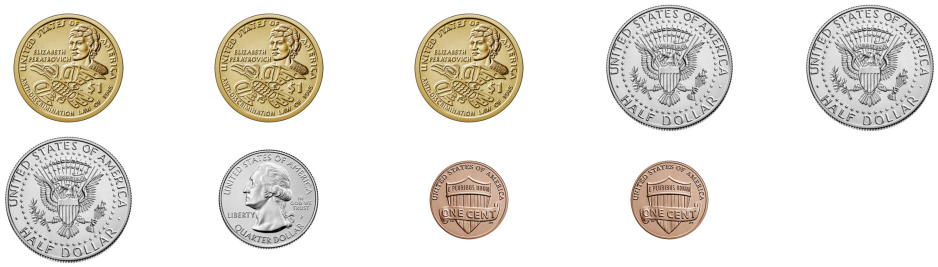	$ 4.77
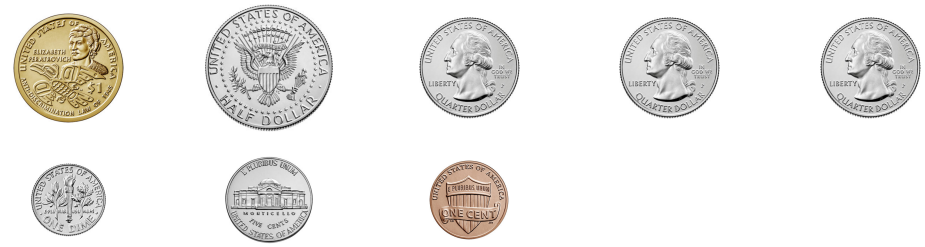	$ 2.41
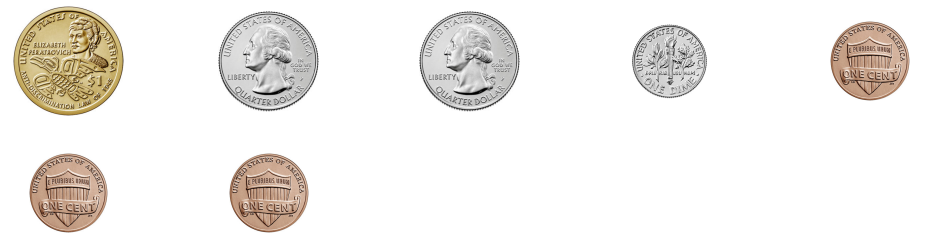	$ 1.63

Coin images from usmint.gov. Not to scale.

For more printable math worksheets, visit www.cuizus.com