Money Worksheets

cuizus

Name: _____ Date: _____

Grade: _____ Score: _____

Count the coins and write the total amount

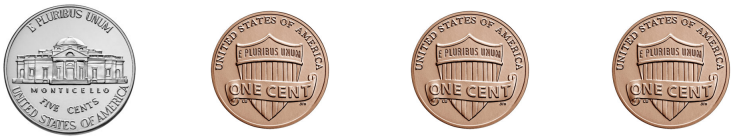	$ 0.08
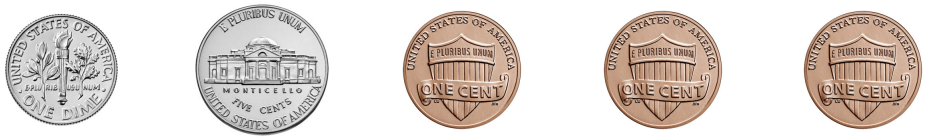	
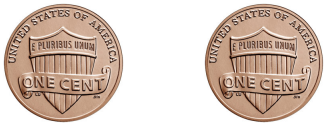	
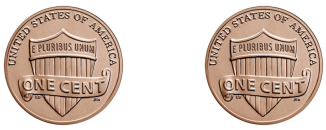	
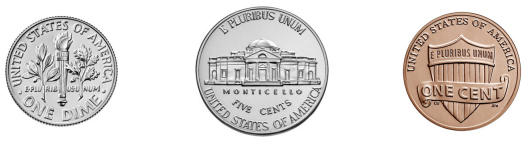	

Coin images from usmint.gov. Not to scale.

Money Worksheets

cuizus

Name: _____ Date: _____

Grade: _____ Score: _____

Count the coins and write the total amount

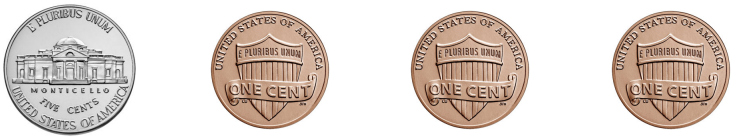	$ 0.08
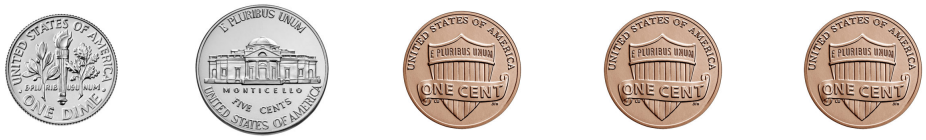	$ 0.18
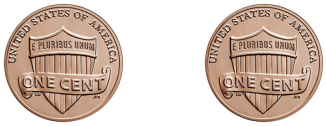	$ 0.02
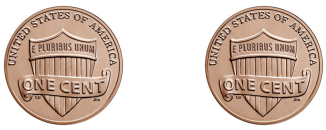	$ 0.02
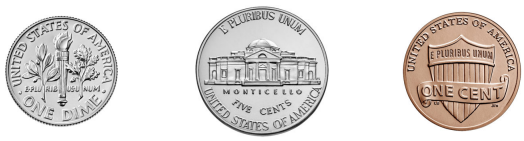	$ 0.16

Coin images from usmint.gov. Not to scale.