Money Worksheets

cuizus

Name: _____ Date: _____

Grade: _____ Score: _____

Count the coins and write the total amount

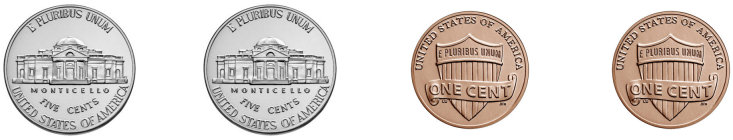	$ 0.12
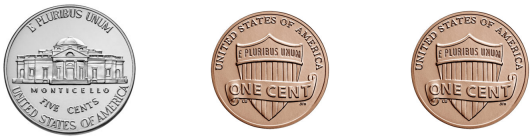	
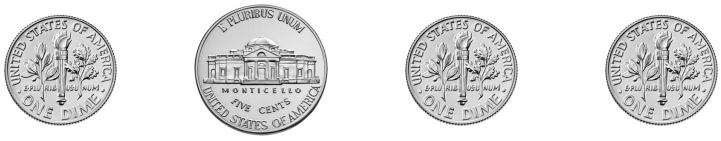	
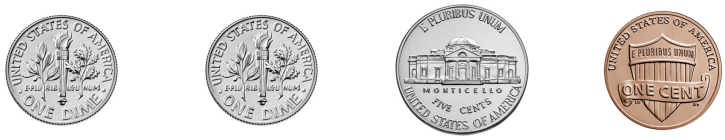	
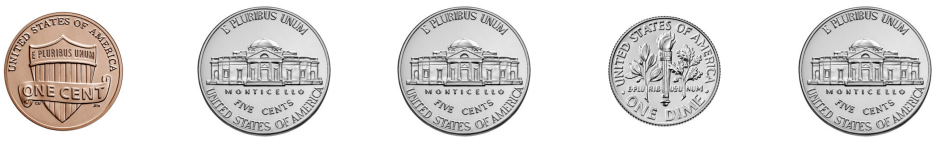	

Coin images from usmint.gov. Not to scale.

Money Worksheets

cuizus

Name: _____ Date: _____

Grade: _____ Score: _____

Count the coins and write the total amount

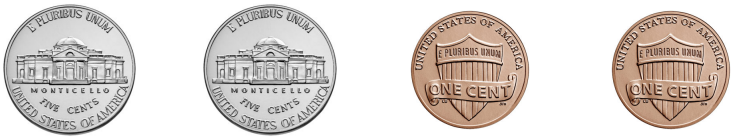	$ 0.12
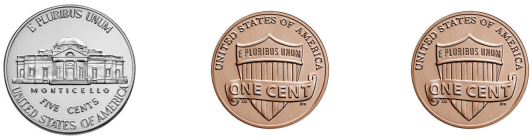	$ 0.07
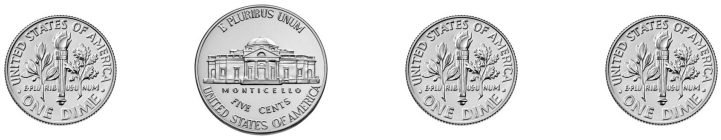	$ 0.35
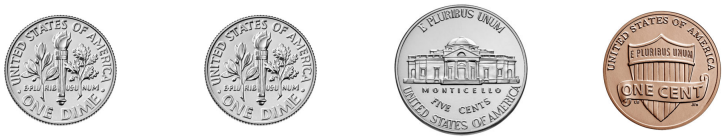	$ 0.26
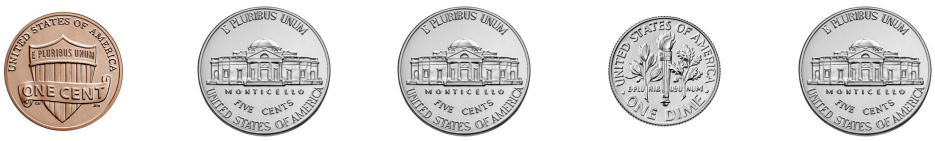	$ 0.26

Coin images from usmint.gov. Not to scale.

For more printable math worksheets, visit www.cuizus.com