Money Worksheets

cuizus

Name: _____ Date: _____

Grade: _____ Score: _____

Count the coins and write the total amount

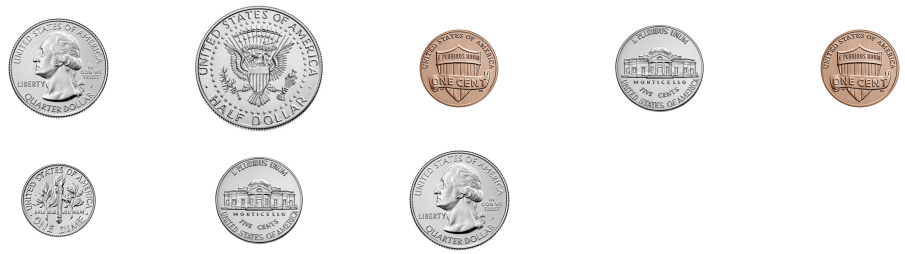	$ 1.22
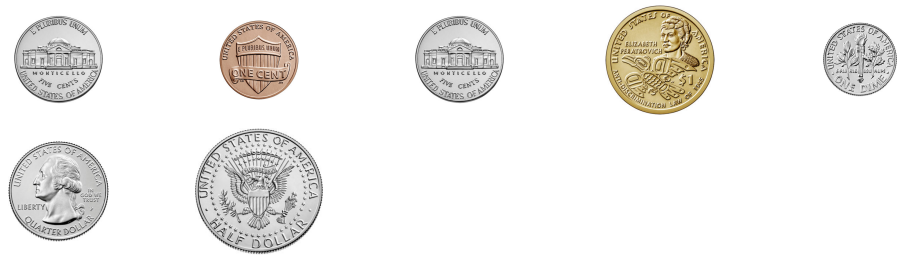	
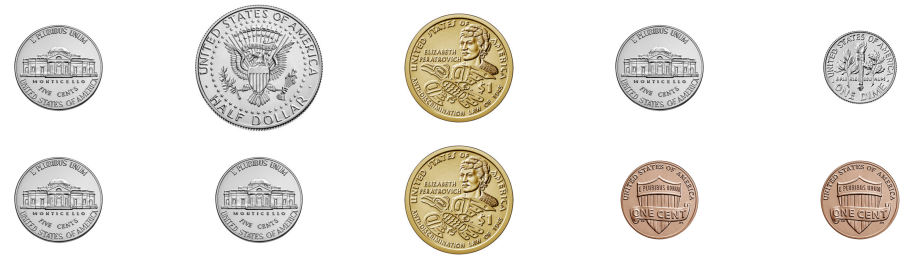	
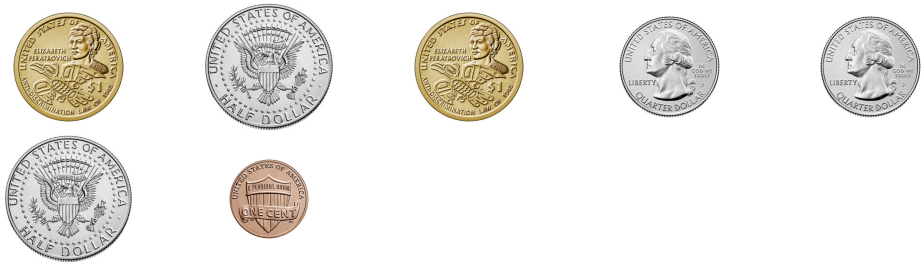	
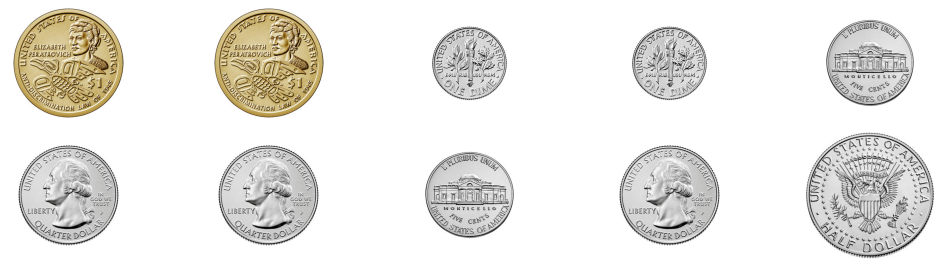	

Coin images from usmint.gov. Not to scale.

Money Worksheets

cuizus

Name: _____ Date: _____

Grade: _____ Score: _____

Count the coins and write the total amount

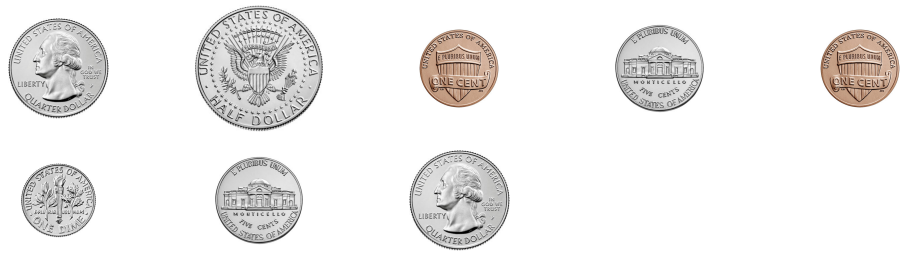	$ 1.22
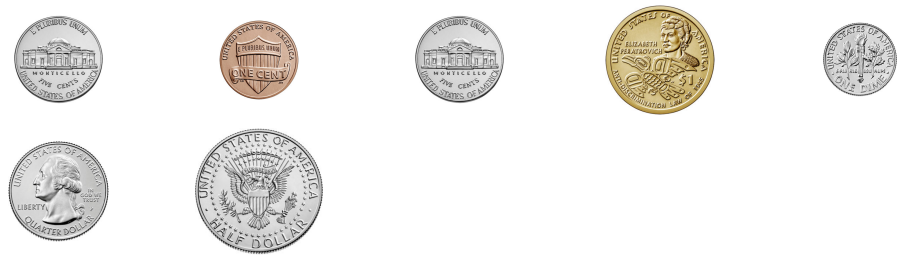	$ 1.96
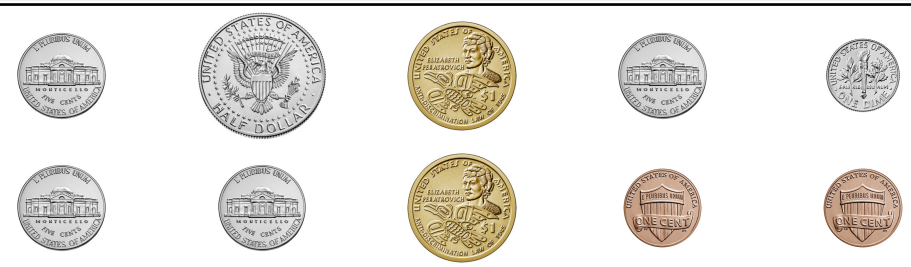	$ 2.82
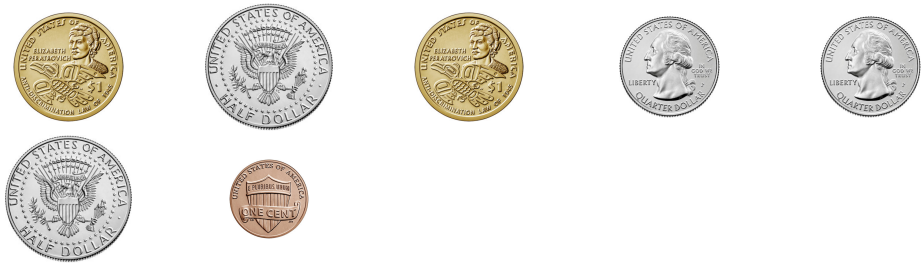	$ 3.51
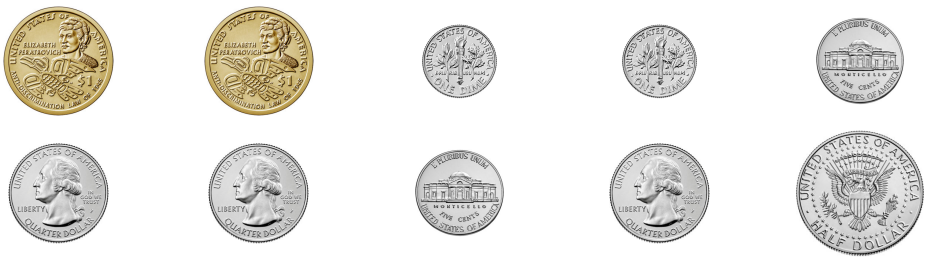	$ 3.55

Coin images from usmint.gov. Not to scale.