# Time worksheet

cuizus

Name: _____ Date: _____

Grade: _____ Score: _____

Draw the hands of the clock for the given time

| | | | |
|---|---|---|---|
| 04:55 | | 02:55 | |
| 04:35 | | 09:10 | |
| 01:45 | | 05:55 | |
| 09:15 | | 01:05 | |
| 08:00 | | 10:20 | |

For more printable math worksheets, visit www.cuizus.com

# Time worksheet

cuizus

Name: _____ Date: _____

Grade: _____ Score: _____

Draw the hands of the clock for the given time

| | | | |
|---|---|---|---|
| 04:55 | 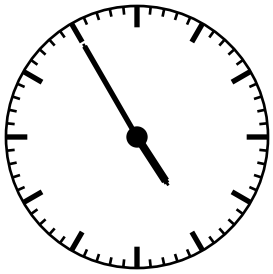 | 02:55 | 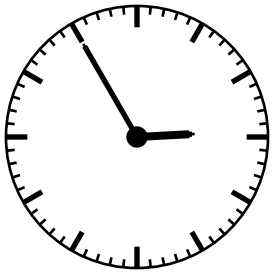 |
| 04:35 | 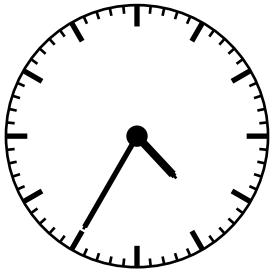 | 09:10 | 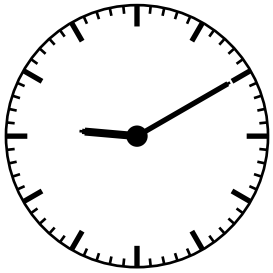 |
| 01:45 | 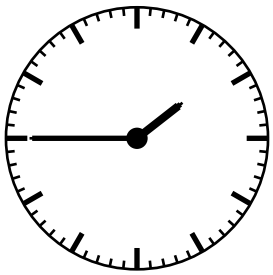 | 05:55 | 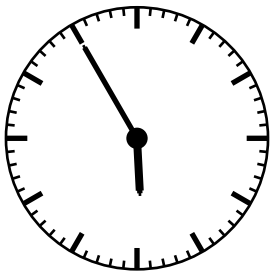 |
| 09:15 | 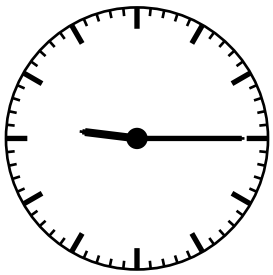 | 01:05 | 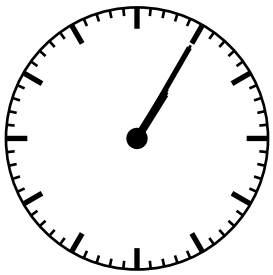 |
| 08:00 | 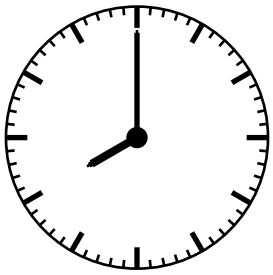 | 10:20 | 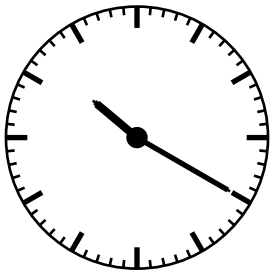 |

For more printable math worksheets, visit www.cuizus.com