Time worksheet

cuizus

Name: _____ Date: _____

Grade: _____ Score: _____

Draw the hands of the clock for the given time

03:00		08:00	
04:00		10:00	
07:00		01:00	
12:00		06:00	
11:00		03:00	

For more printable math worksheets, visit www.cuizus.com

Time worksheet

cuizus

Name: _____ Date: _____

Grade: _____ Score: _____

Draw the hands of the clock for the given time

03:00	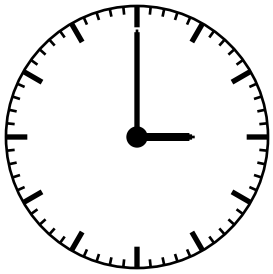	08:00	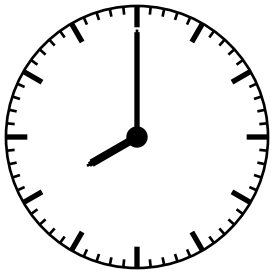
04:00	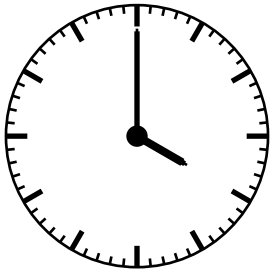	10:00	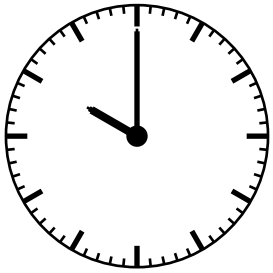
07:00	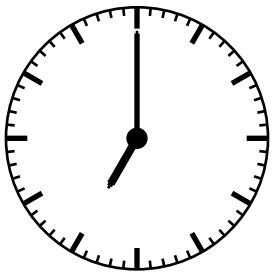	01:00	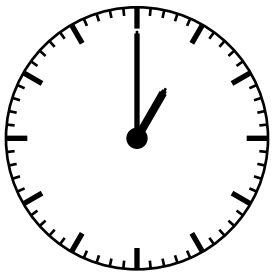
12:00	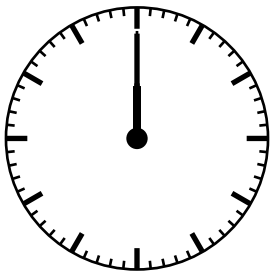	06:00	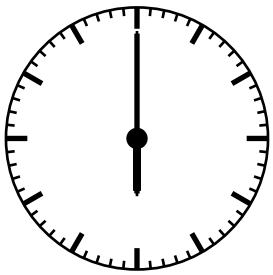
11:00	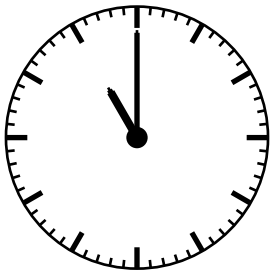	03:00	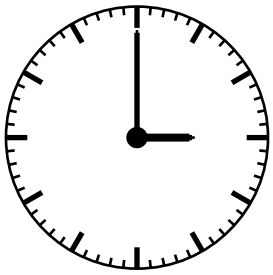

For more printable math worksheets, visit www.cuizus.com