Time worksheet

cuizus

Name: _____ Date: _____

Grade: _____ Score: _____

Draw the hands of the clock for the given time

06:00		06:30	
04:30		09:30	
10:00		09:00	
08:00		11:30	
05:30		05:00	

For more printable math worksheets, visit www.cuizus.com

Time worksheet

cuizus

Name: _____ Date: _____

Grade: _____ Score: _____

Draw the hands of the clock for the given time

06:00	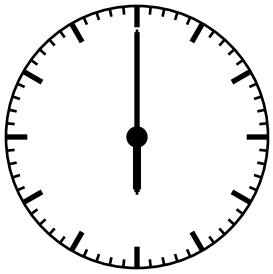	06:30	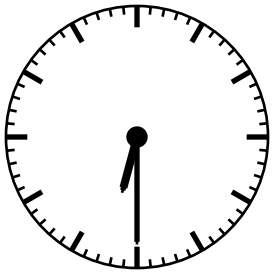
04:30	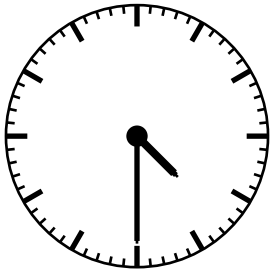	09:30	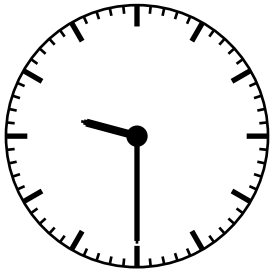
10:00	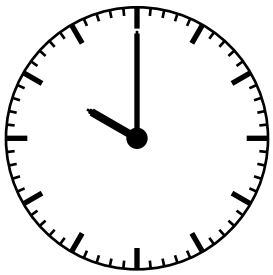	09:00	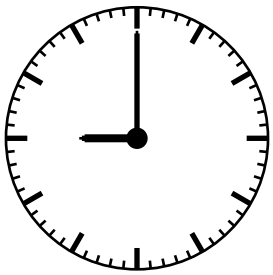
08:00	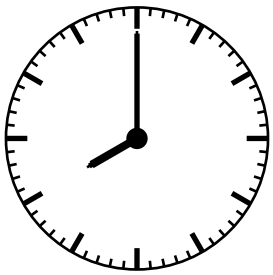	11:30	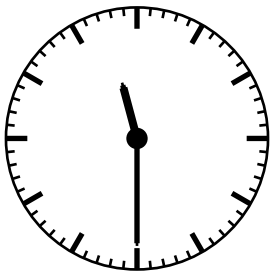
05:30	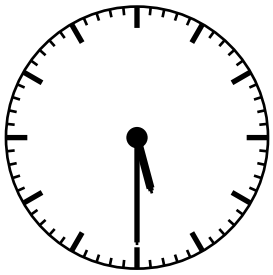	05:00	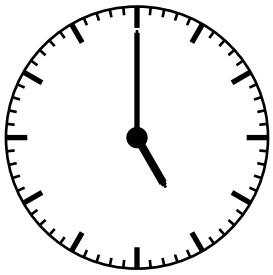

For more printable math worksheets, visit www.cuizus.com