Time worksheet

cuizus

Name: _____ Date: _____

Grade: _____ Score: _____

Draw the hands of the clock for the given time

11:00		08:45	
04:00		12:15	
02:00		05:45	
03:00		05:00	
09:00		12:30	

For more printable math worksheets, visit www.cuizus.com

Time worksheet

cuizus

Name: _____ Date: _____

Grade: _____ Score: _____

Draw the hands of the clock for the given time

11:00	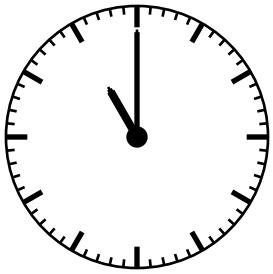	08:45	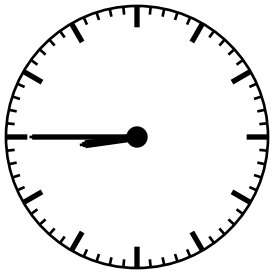
04:00	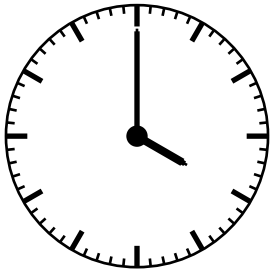	12:15	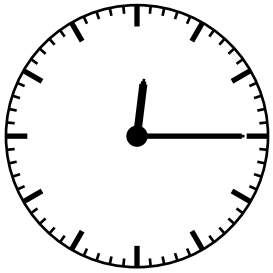
02:00	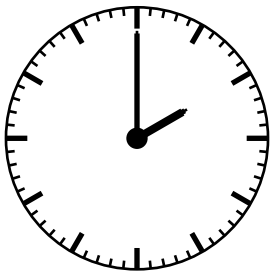	05:45	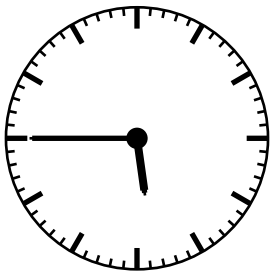
03:00	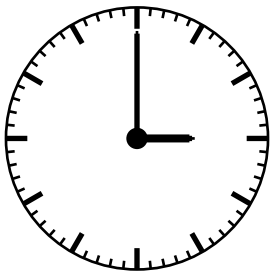	05:00	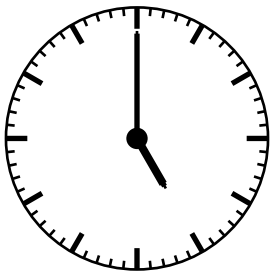
09:00	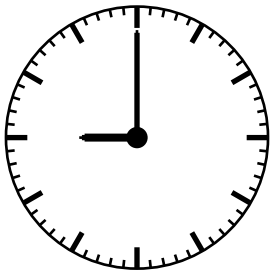	12:30	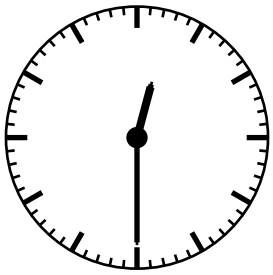

For more printable math worksheets, visit www.cuizus.com