Time worksheet

cuizus

Name: _____ Date: _____

Grade: _____ Score: _____

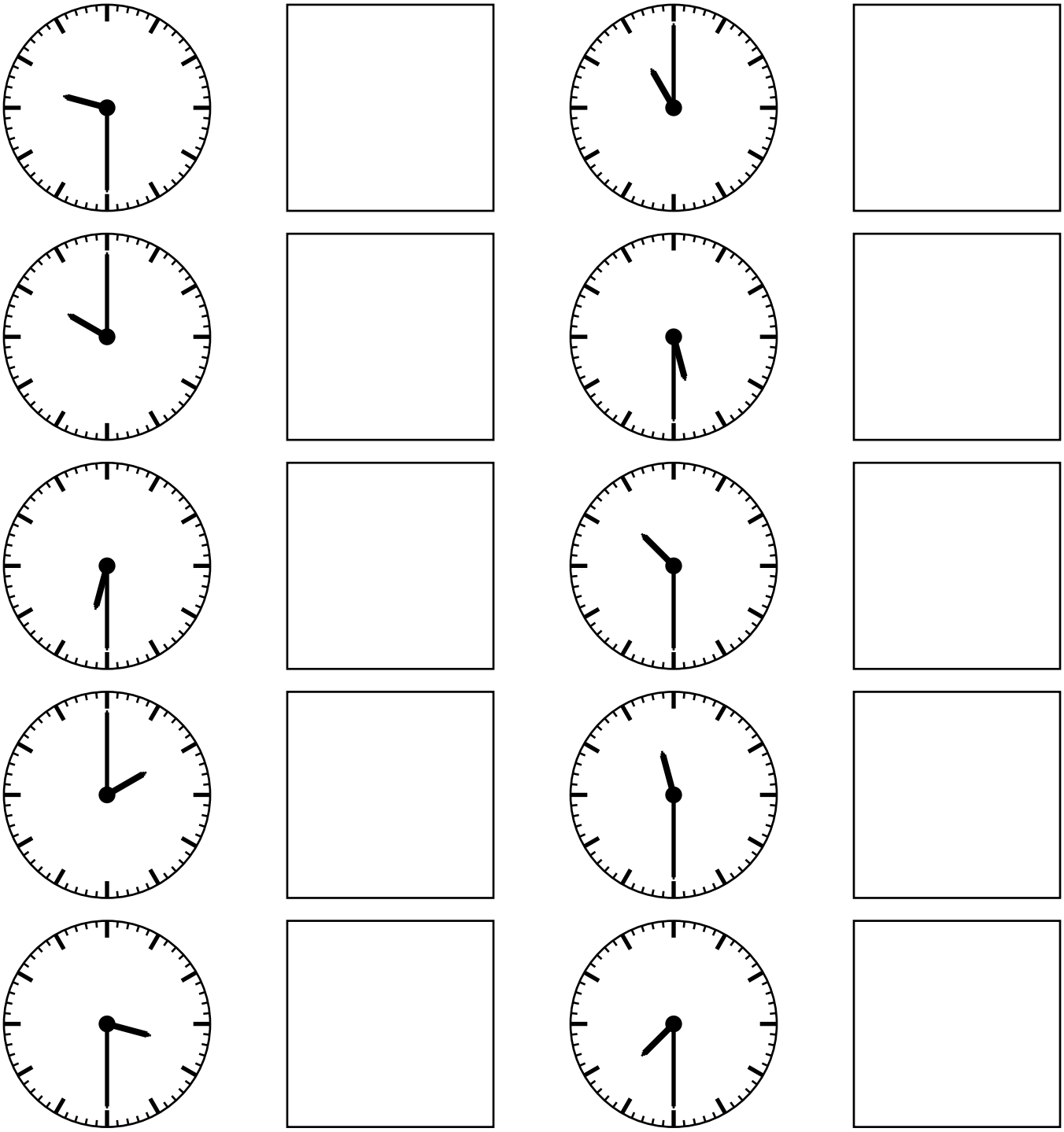

Write the time on the clock in the given boxes

For more printable math worksheets, visit www.cuizus.com

Time worksheet

cuizus

Name: _____ Date: _____

Grade: _____ Score: _____

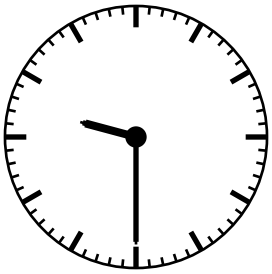

Write the time on the clock in the given boxes

09:30

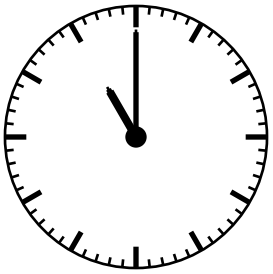

11:00

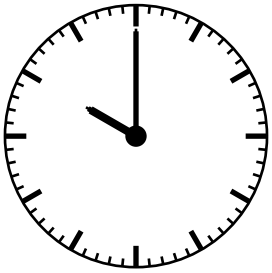

10:00

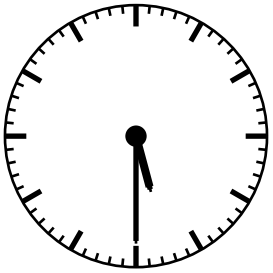

05:30

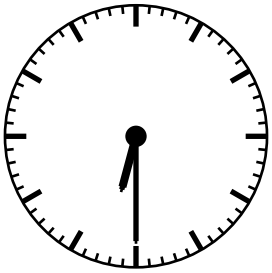

06:30

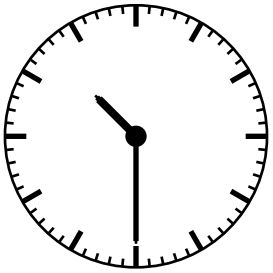

10:30

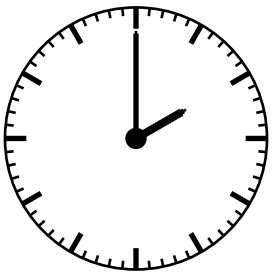

02:00

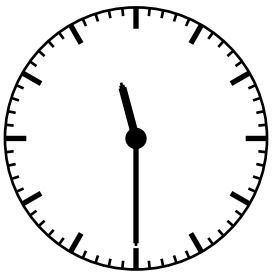

11:30

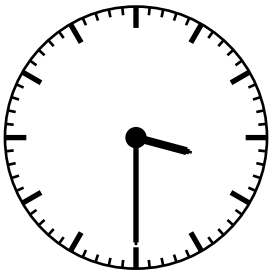

03:30

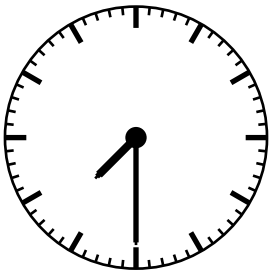

07:30

For more printable math worksheets, visit www.cuizus.com