Time worksheet

cuizus

Name: _____ Date: _____

Grade: _____ Score: _____

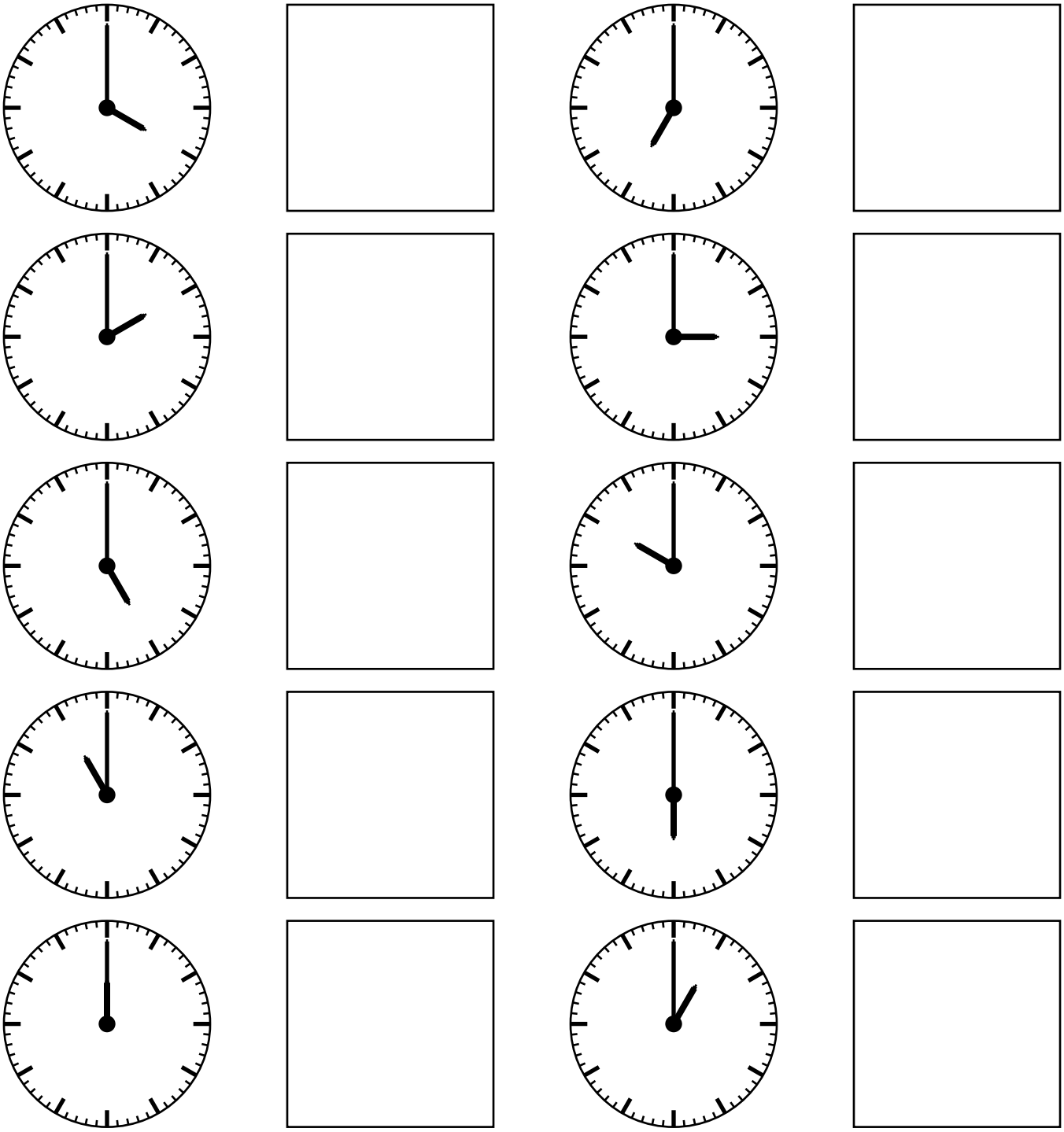

Write the time on the clock in the given boxes

For more printable math worksheets, visit www.cuizus.com

Time worksheet

cuizus

Name: _____ Date: _____

Grade: _____ Score: _____

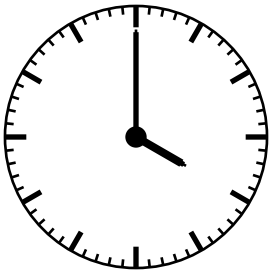

Write the time on the clock in the given boxes

04:00

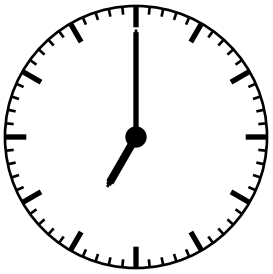

07:00

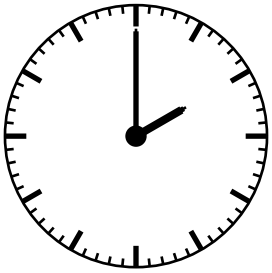

02:00

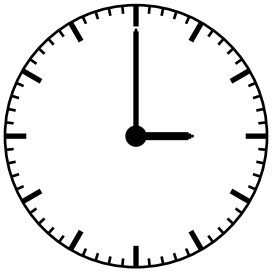

03:00

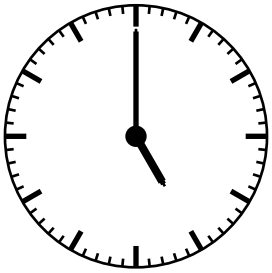

05:00

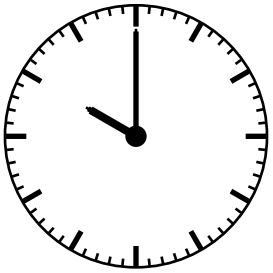

10:00

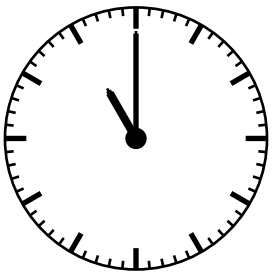

11:00

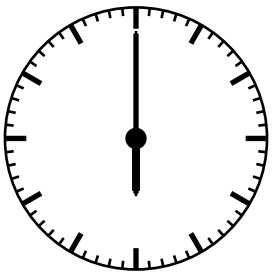

06:00

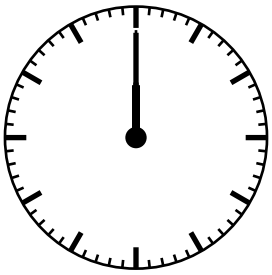

12:00

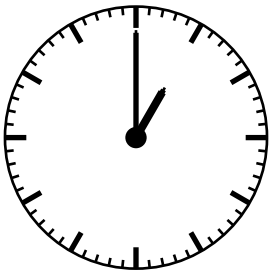

01:00

For more printable math worksheets, visit www.cuizus.com