Time worksheet

cuizus

Name: _____ Date: _____

Grade: _____ Score: _____

Write the time or draw the hands of the clock whichever is missing

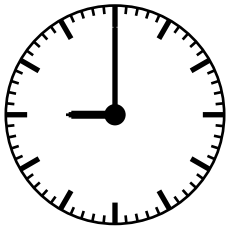		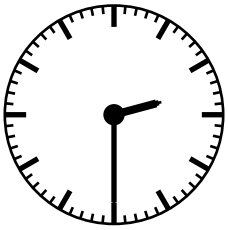		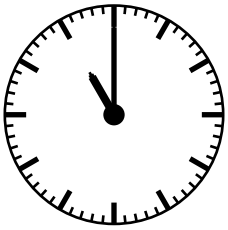	
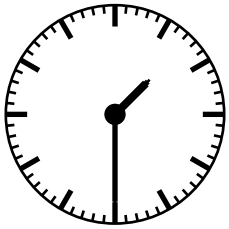		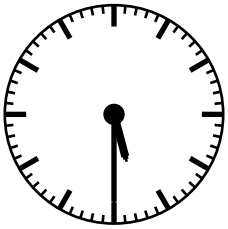		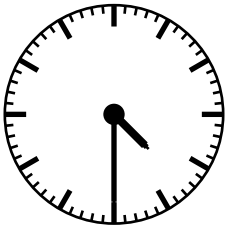	
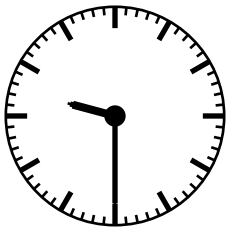		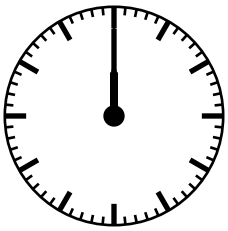		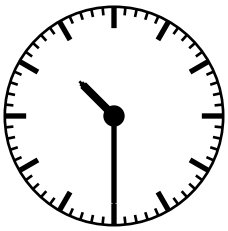	
06:00	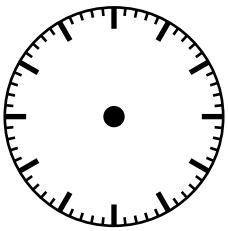	04:00	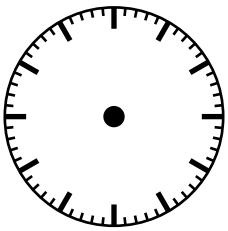	10:00	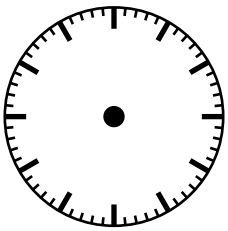
02:00	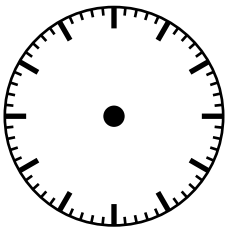	07:00	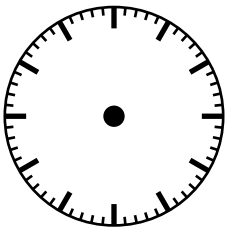	08:00	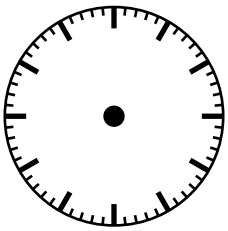
03:30	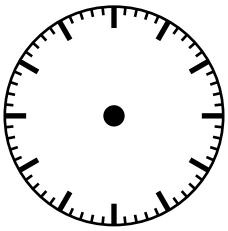	07:30	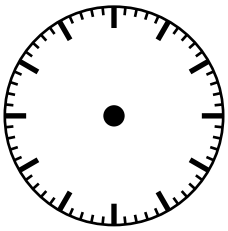	03:00	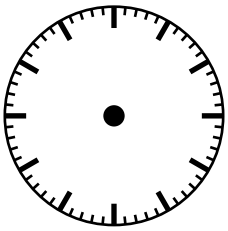

For more printable math worksheets, visit www.cuizus.com

Time worksheet

cuizus

Name: _____ Date: _____

Grade: _____ Score: _____

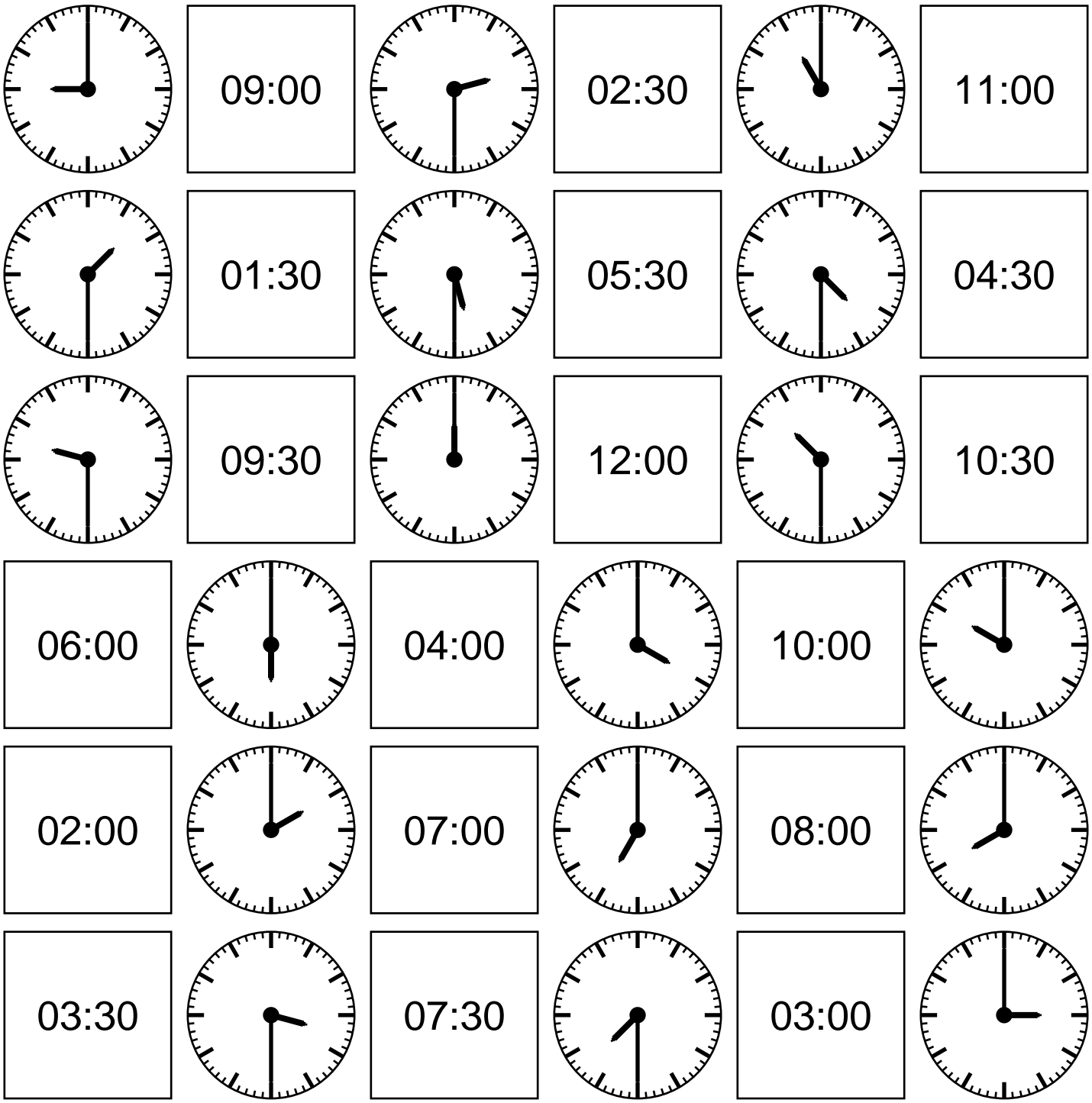

Write the time or draw the hands of the clock whichever is missing

For more printable math worksheets, visit www.cuizus.com