Time worksheet

cuizus

Name: _____ Date: _____

Grade: _____ Score: _____

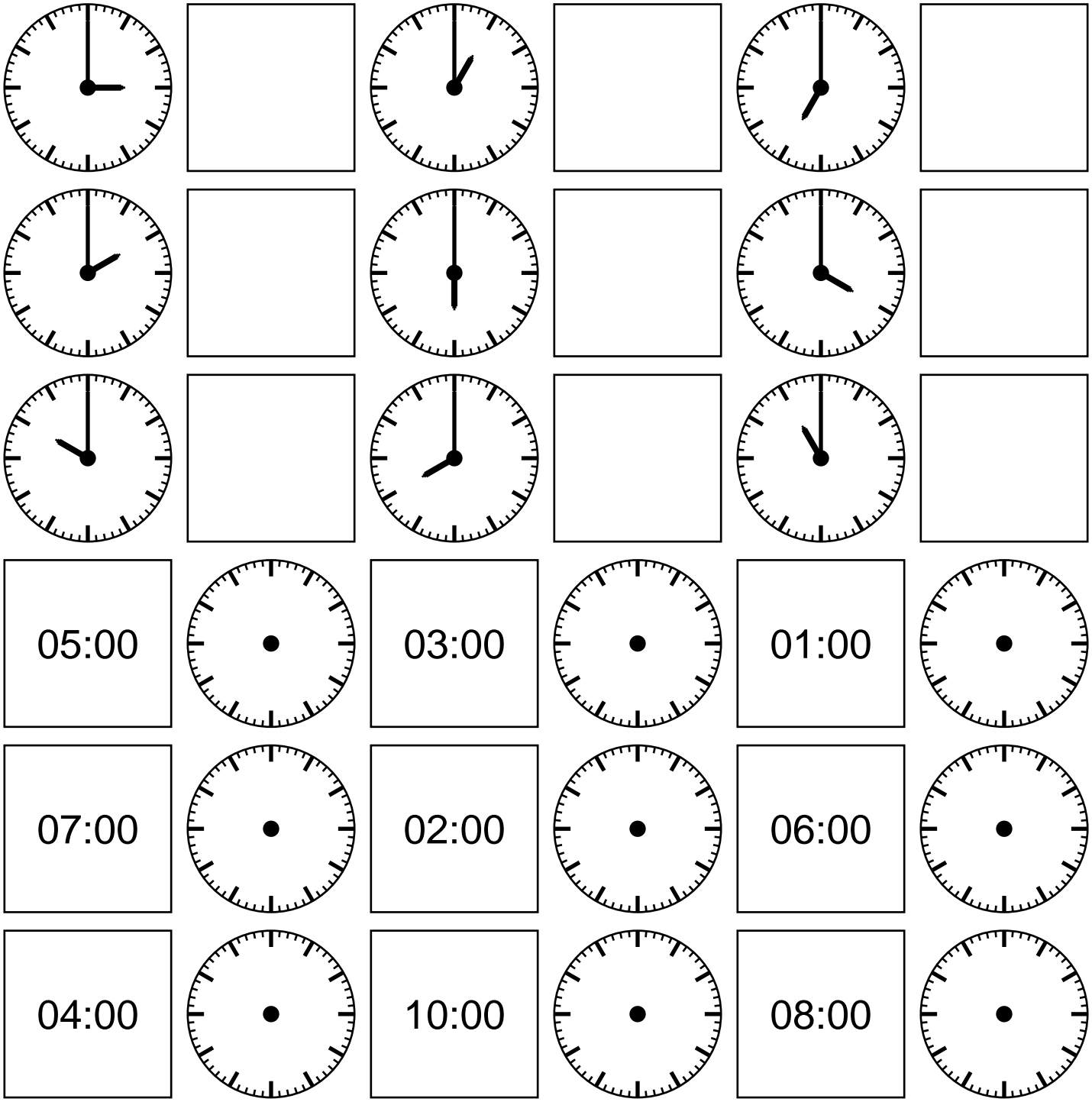

Write the time or draw the hands of the clock whichever is missing

For more printable math worksheets, visit www.cuizus.com

Time worksheet

cuizus

Name: _____ Date: _____

Grade: _____ Score: _____

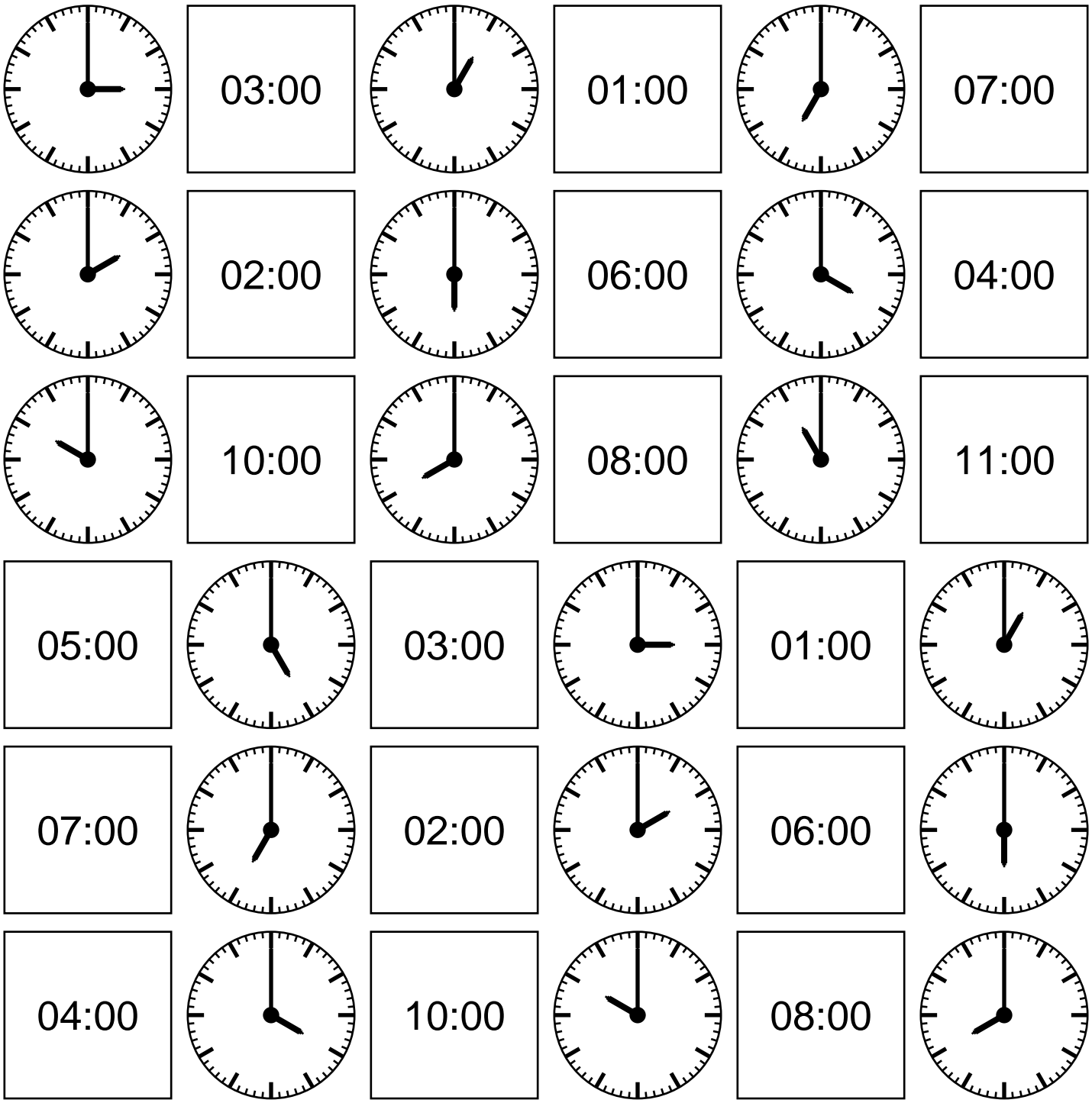

Write the time or draw the hands of the clock whichever is missing

For more printable math worksheets, visit www.cuizus.com