Time worksheet

cuizus

Name: _____ Date: _____

Grade: _____ Score: _____

Write the time or draw the hands of the clock whichever is missing

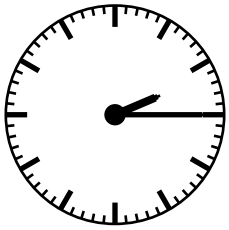		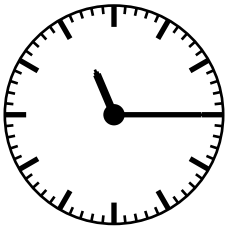		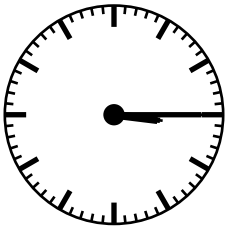	
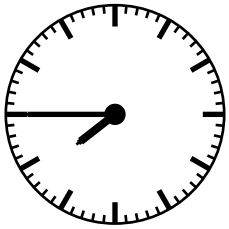		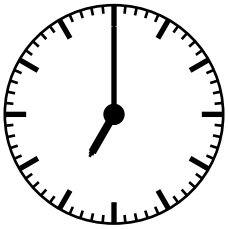		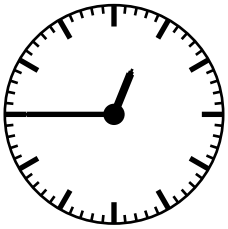	
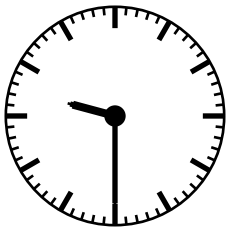		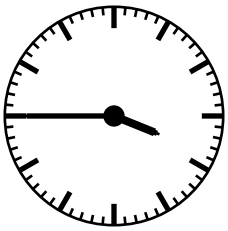		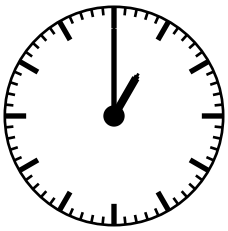	
11:30	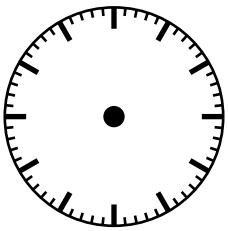	01:45	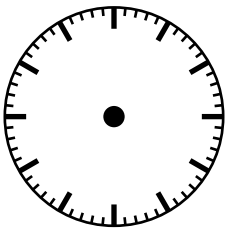	01:30	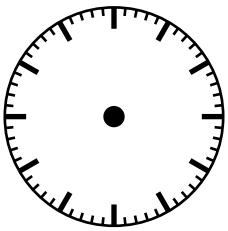
12:00	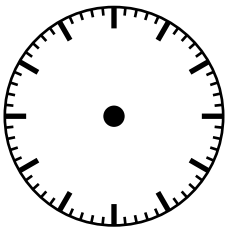	10:15	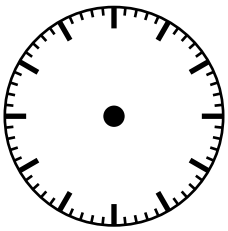	10:45	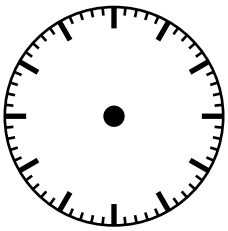
05:15	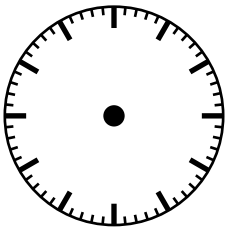	11:45	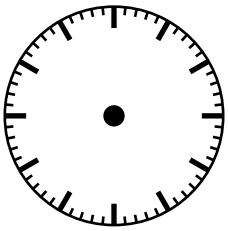	02:45	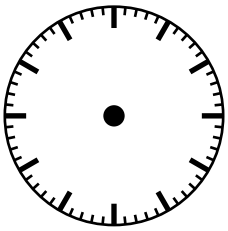

For more printable math worksheets, visit www.cuizus.com

Time worksheet

cuizus

Name: _____ Date: _____

Grade: _____ Score: _____

Write the time or draw the hands of the clock whichever is missing

	02:15		11:15		03:15
	07:45		07:00		12:45
	09:30		03:45		01:00
11:30		01:45		01:30	
12:00		10:15		10:45	
05:15		11:45		02:45	

For more printable math worksheets, visit www.cuizus.com