Time worksheet

cuizus

Name: _____ Date: _____

Grade: _____ Score: _____

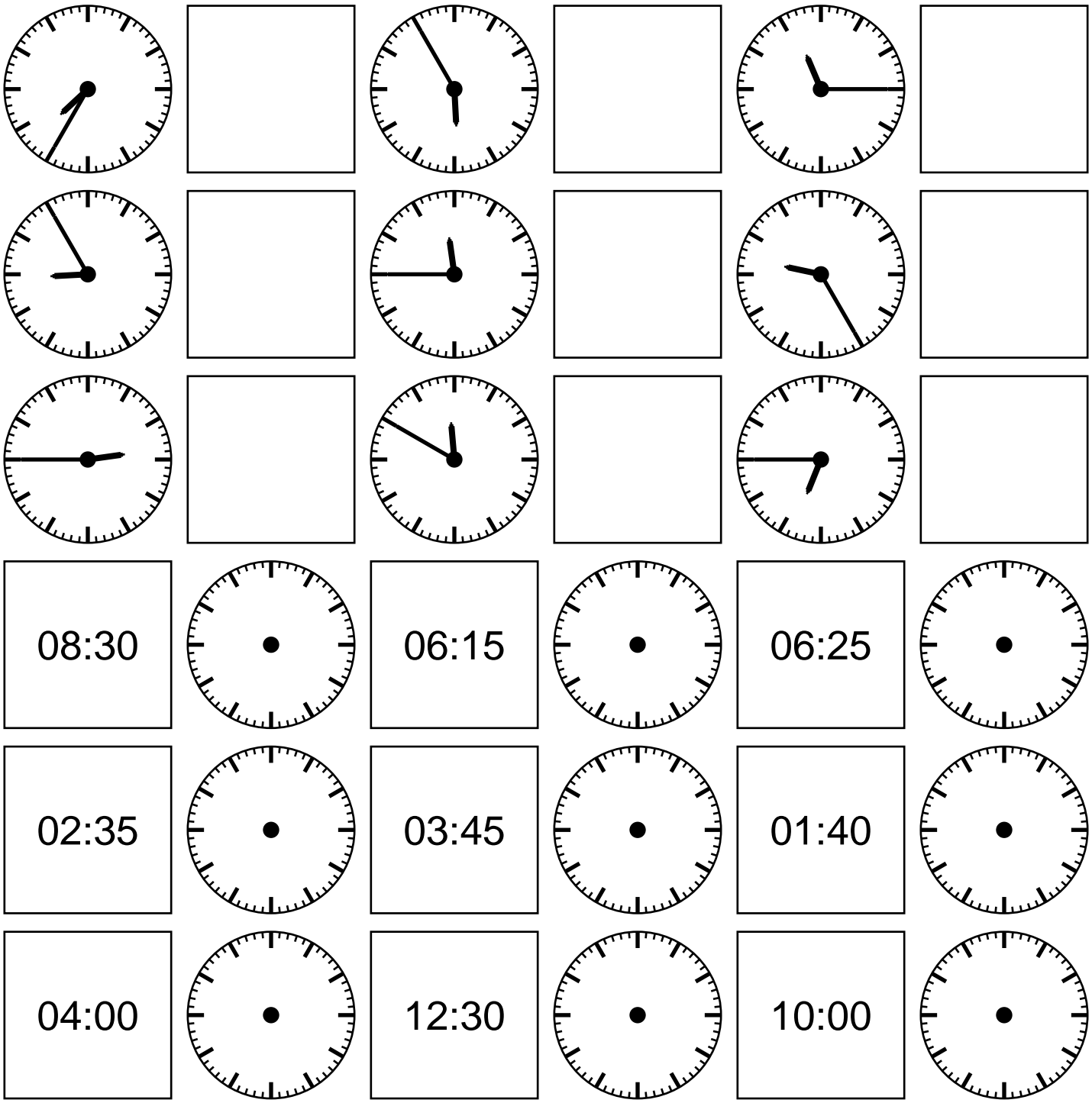

Write the time or draw the hands of the clock whichever is missing

For more printable math worksheets, visit www.cuizus.com

Time worksheet

cuizus

Name: _____ Date: _____

Grade: _____ Score: _____

Write the time or draw the hands of the clock whichever is missing

	07:35		05:55		11:15
	08:55		11:45		09:25
	02:45		11:50		06:45
08:30		06:15		06:25	
02:35		03:45		01:40	
04:00		12:30		10:00	

For more printable math worksheets, visit www.cuizus.com