Time worksheet

cuizus

Name: _____ Date: _____

Grade: _____ Score: _____

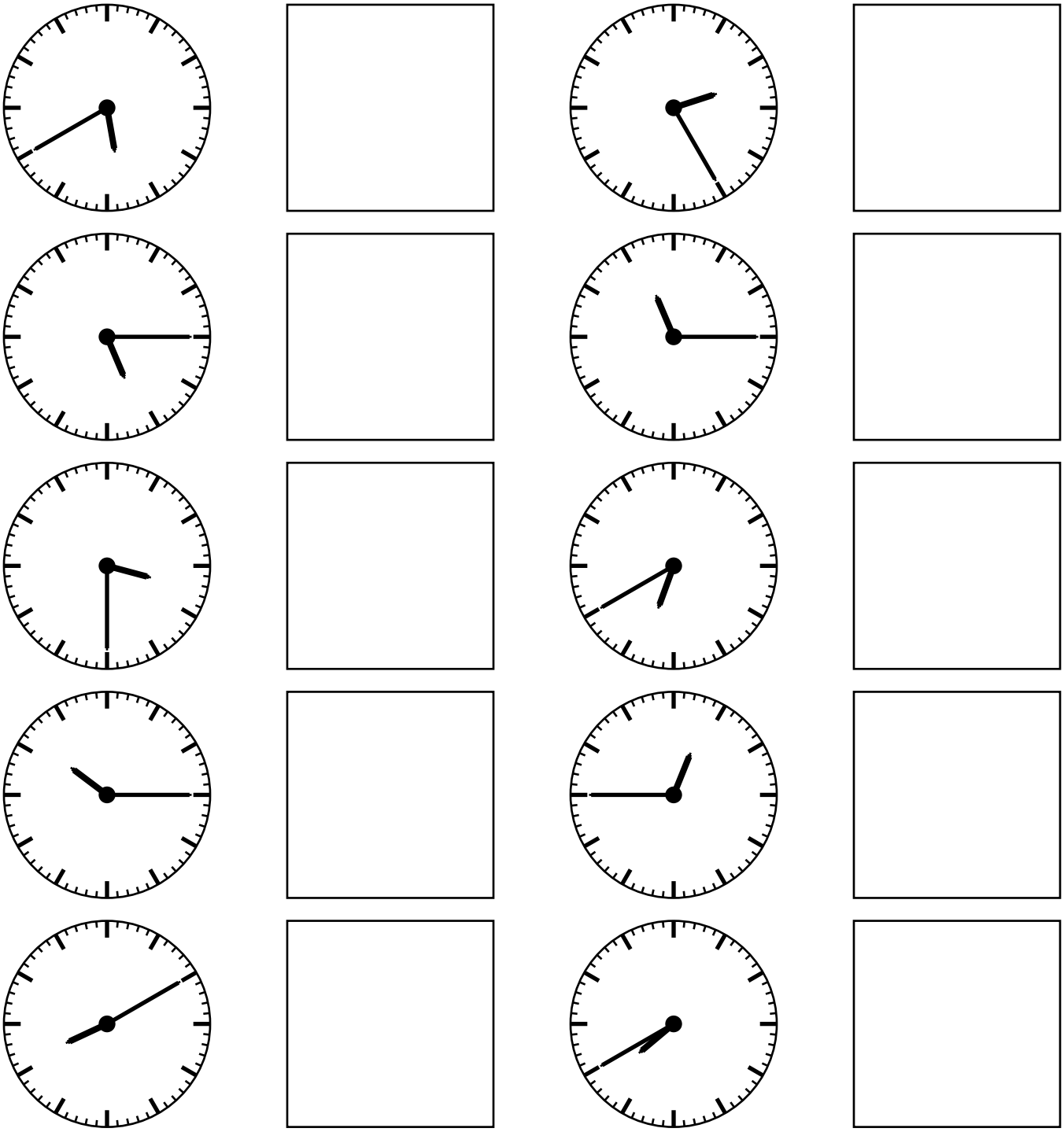

Write the time on the clock in the given boxes

For more printable math worksheets, visit www.cuizus.com

Time worksheet

cuizus

Name: _____ Date: _____

Grade: _____ Score: _____

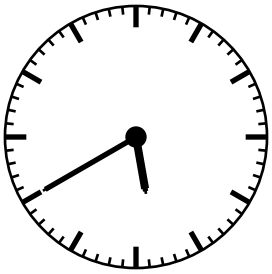

Write the time on the clock in the given boxes

05:40

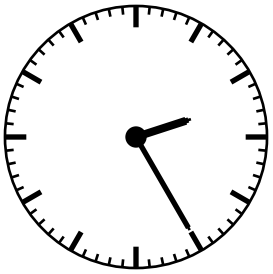

02:25

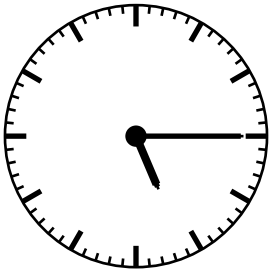

05:15

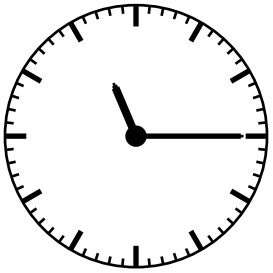

11:15

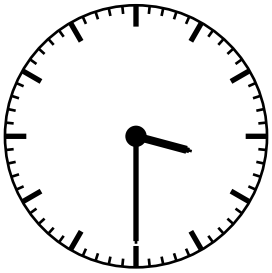

03:30

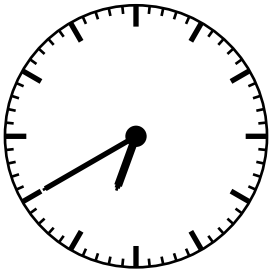

06:40

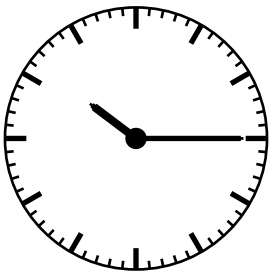

10:15

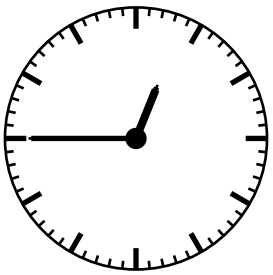

12:45

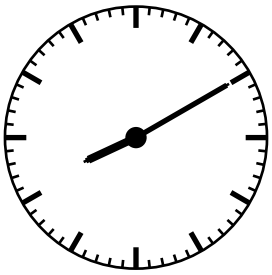

08:10

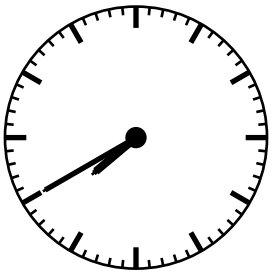

07:40

For more printable math worksheets, visit www.cuizus.com